ROSYTH SCHOOL
PRIMARY 1
MATHEMATICS
TOPICAL TEST 1

Name _____ ( ) Marks ___ / 20

Class P 1 - _____ Date _____

Duration 30 minutes Parent s Signature _____

Read the questions carefully Answer **all** questions
(10 x 2 = 20 marks)

1 Match the numbers and words

five •	• 7
	• 4
seven •	• 5

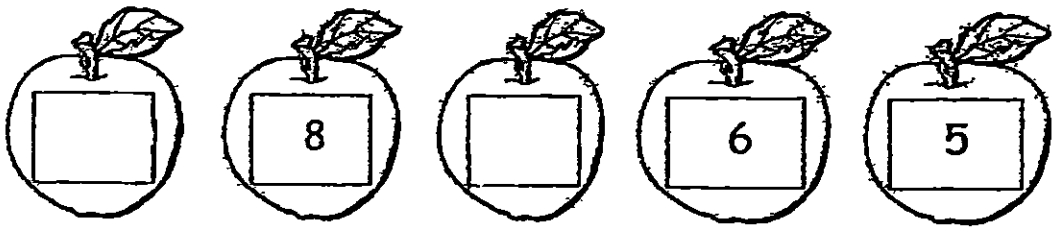

2 Fill in the missing numbers in the boxes

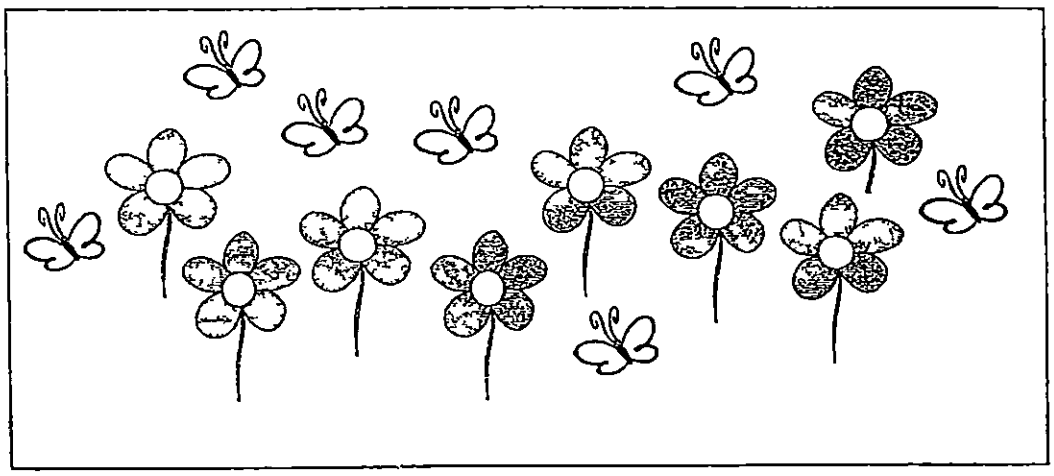

3 Study the picture below carefully
Circle the correct answer

The number of flowers is the same as / greater than /

smaller than the number of butterflies

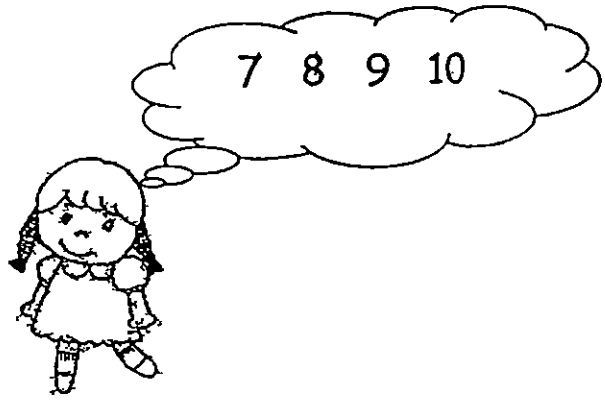

4 May is thinking of a number
It is **between** 7 and 10
It is **not** 8

The number is

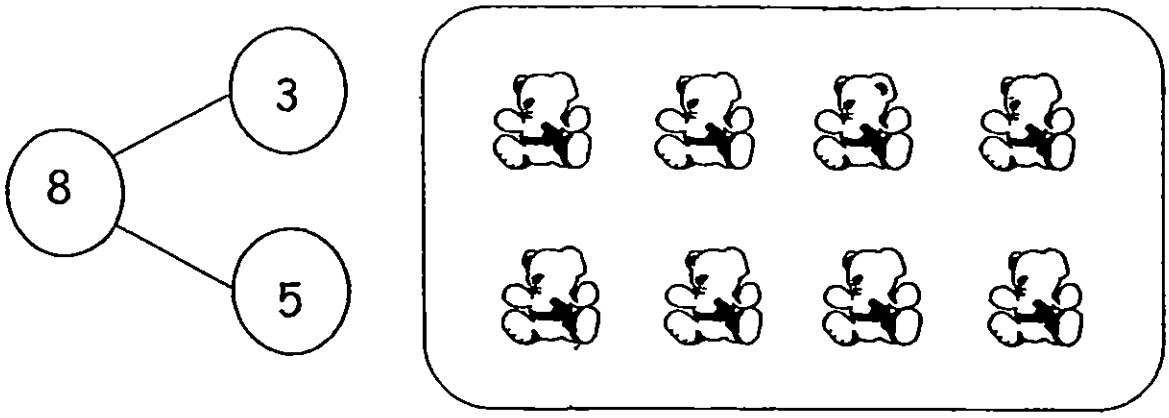

5 Study the number bond carefully
Draw a line in the picture to show the two parts

---

6 Study the picture carefully Complete the number bond

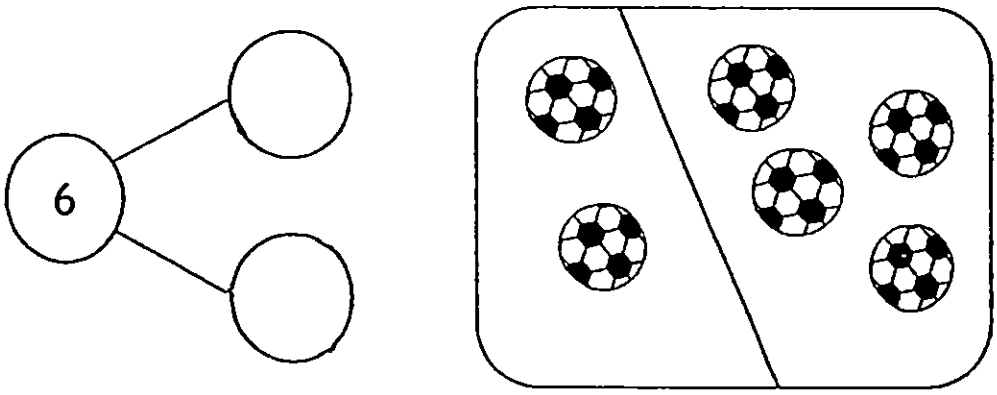

Use the picture below to answer questions 7 and 8

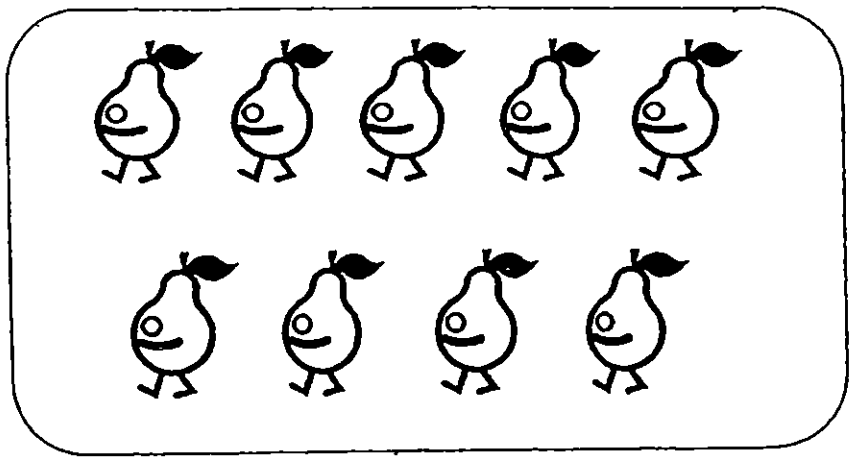

7 2 and ☐ make 9

8 ☐ and 4 make 9

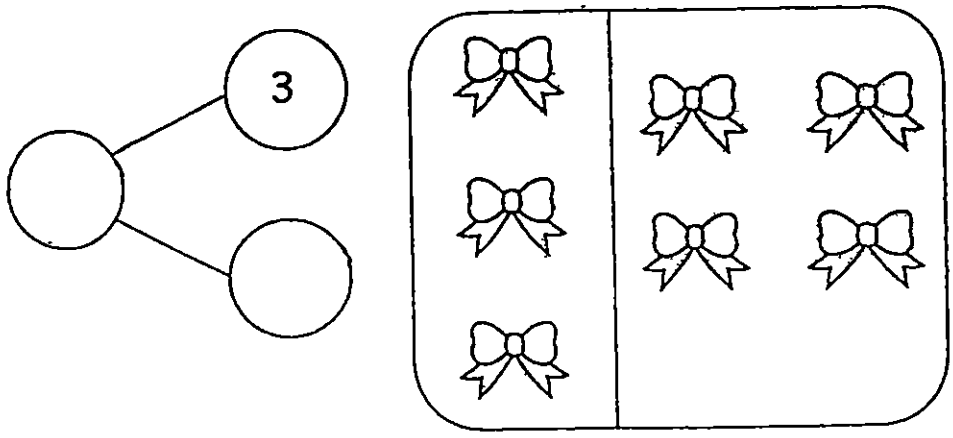

9 Study the picture carefully Complete the number bond

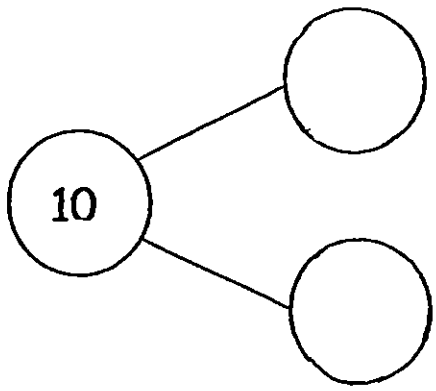

10 Two numbers make up the number bond of 10
One of the numbers is **smaller than 1**
What are the two numbers?
Complete the number bond below

- End of paper -

ROSYTH SCHOOL
PRIMARY 1
MATHEMATICS

Name _____ ( ) Marks 30

Class P 1 - _____ Date 7 March 13

Duration 30 minutes Parent s Signature _____

Read the questions carefully Answer **all** questions
Each question carries 2 marks

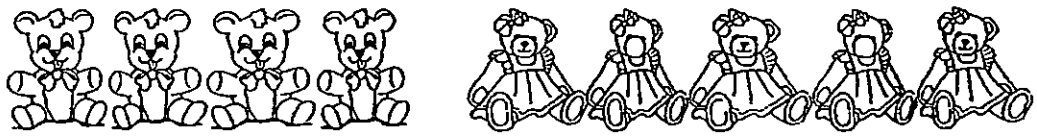

1 Write an addition sentence using the picture

[ ] + [ ] = [ ]

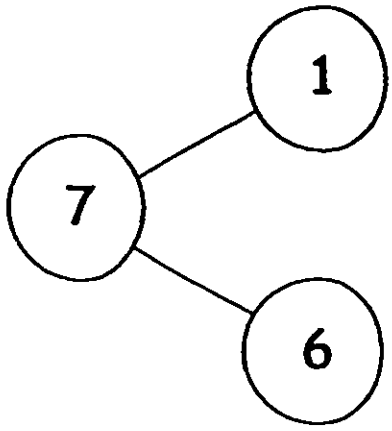

2 Write two addition sentences using the number bond given.

[ ] + [ ] = [ ]

[ ] + [ ] = [ ]

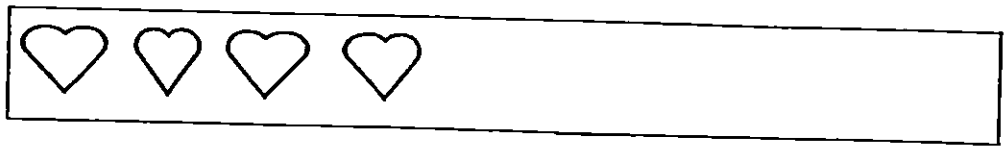

3 There are 4 hearts Draw 4 more hearts

4 + 4 = ☐

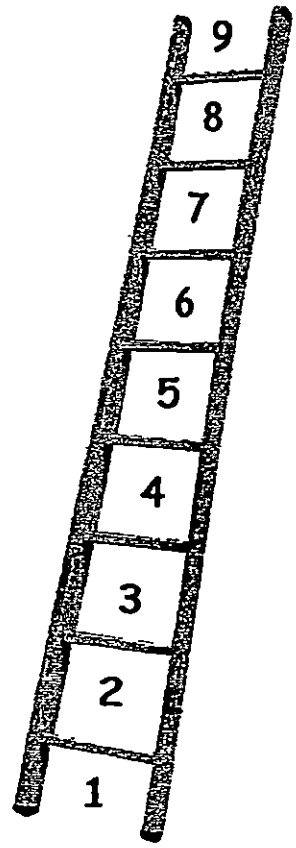

4 Fill in the blanks with the correct numbers

(a) 2 + 3 = ☐

(b) 6 + ☐ = 8

5

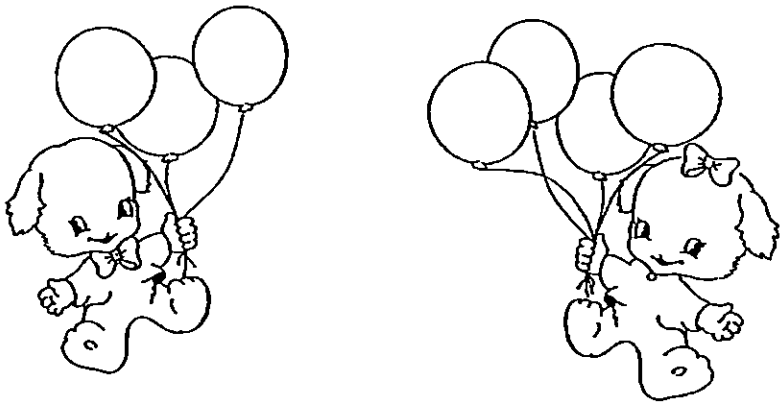

How many balloons are there altogether?

There are ☐ balloons altogether

6

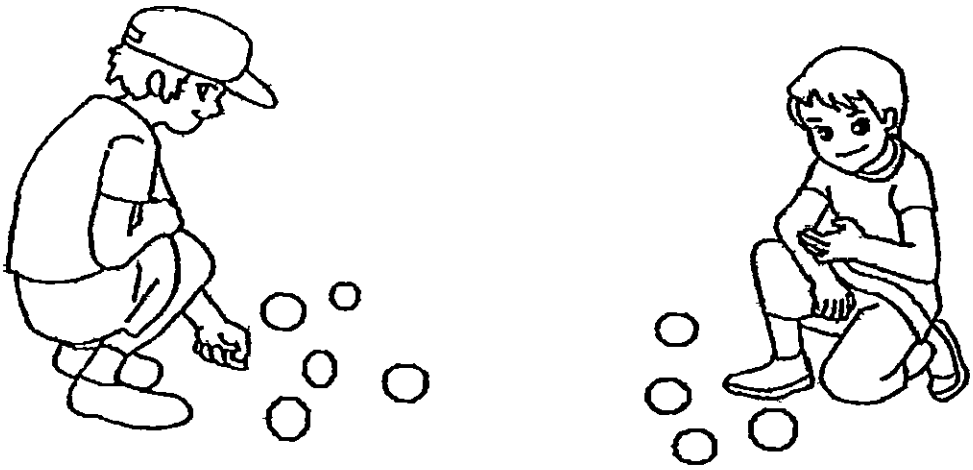

How many marbles do the two boys have altogether?

They have ☐ marbles altogether

7 Fill in the blanks with the correct numbers

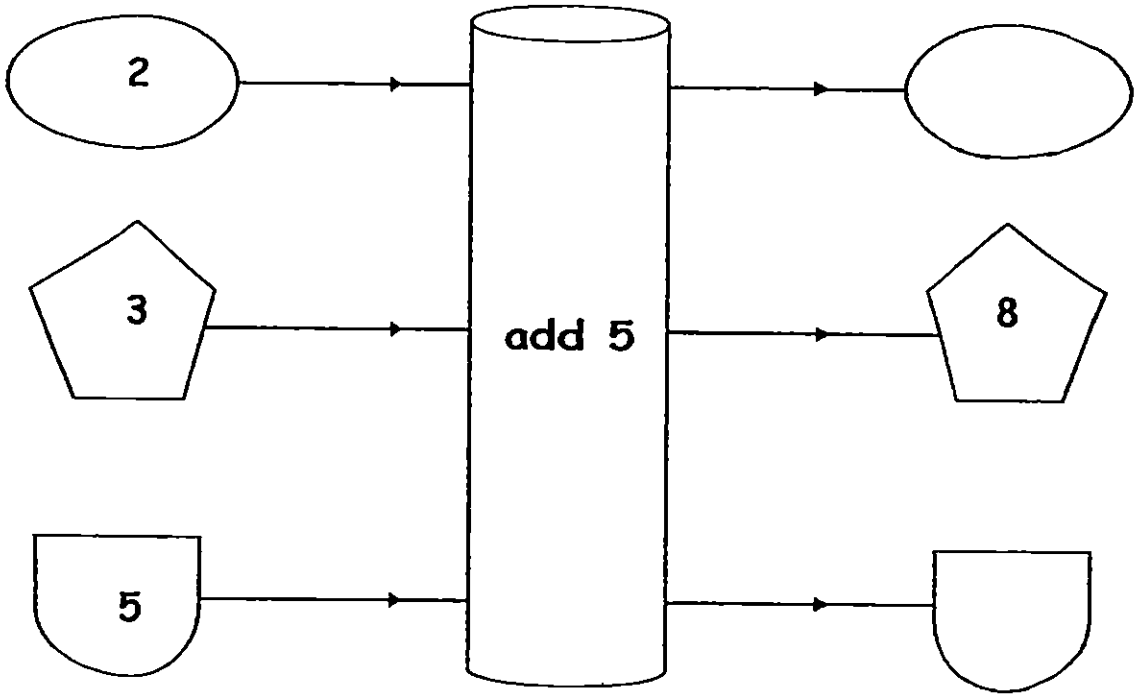

8 Write a subtraction sentence using the picture below

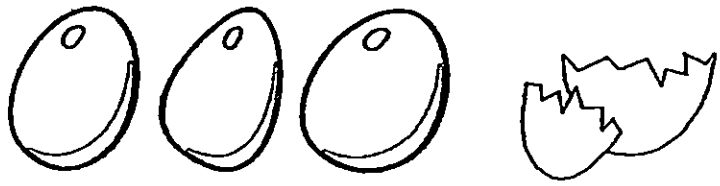

4 - ☐ = ☐

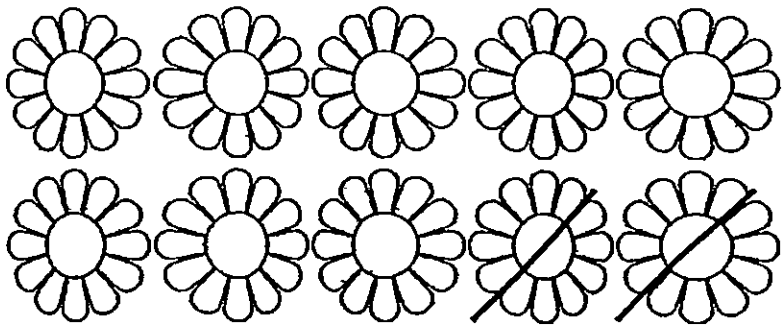

9 Write a subtraction sentence using the picture given

[ ] (-) [ ] (=) [ ]

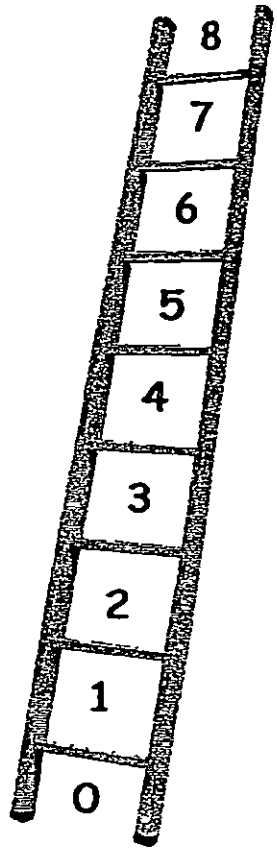

10 Fill in the blanks with the correct numbers

(a) [4] (-) [3] (=) [ ]

(b) [8] (-) [ ] (=) [8]

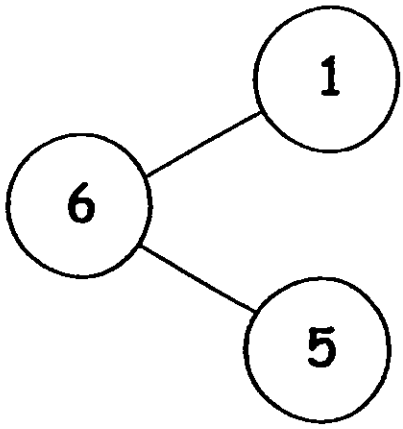

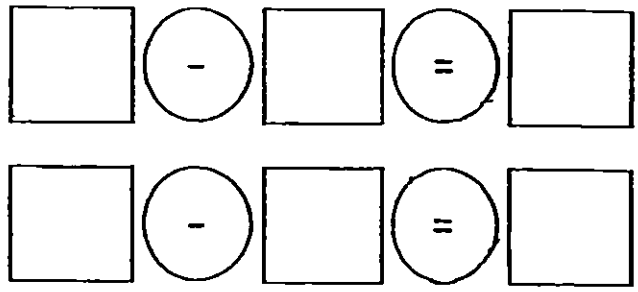

11 Write two subtraction sentences using the number bond given

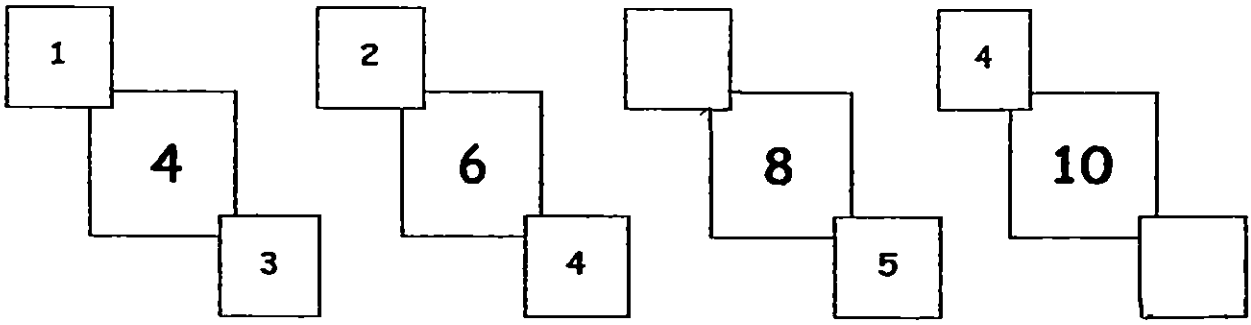

12 Study the pattern carefully
Fill in the blanks with the correct numbers

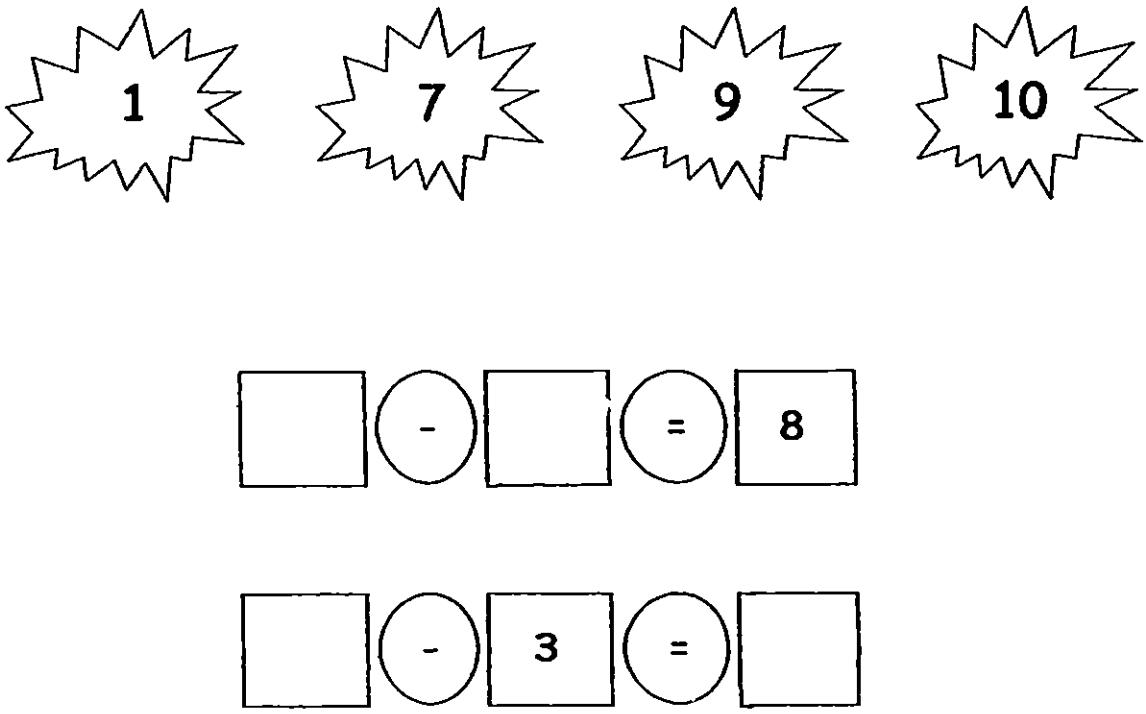

13 Make two subtraction sentences using the numbers given.
You may use each number <u>once</u> only

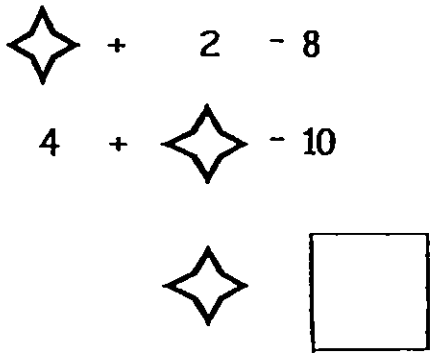

14 Study the pattern carefully
Fill in the blank with the correct number

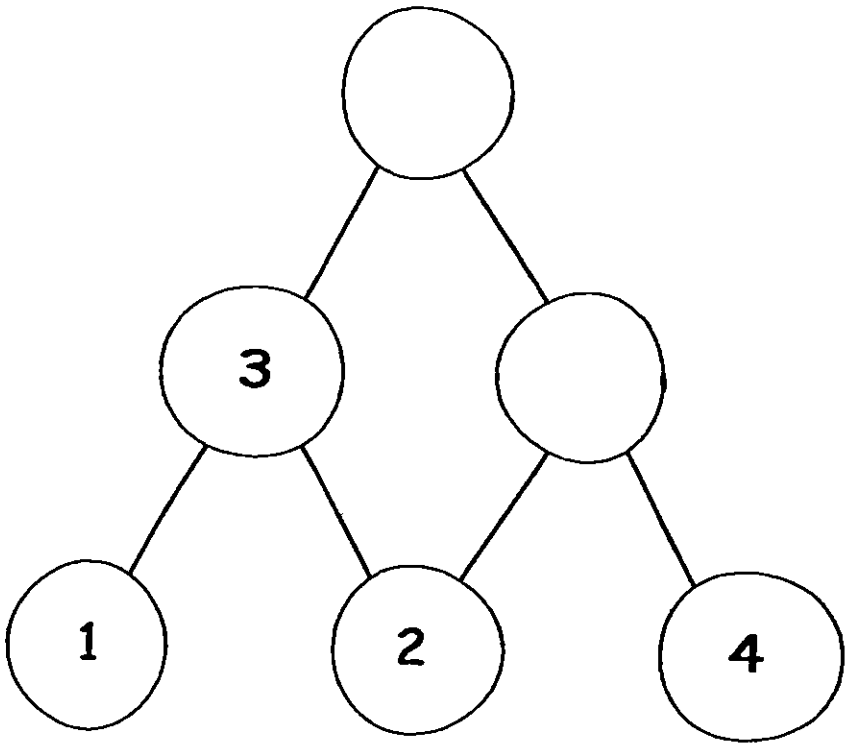

15 Study the pattern carefully
Fill in the blanks with the correct numbers

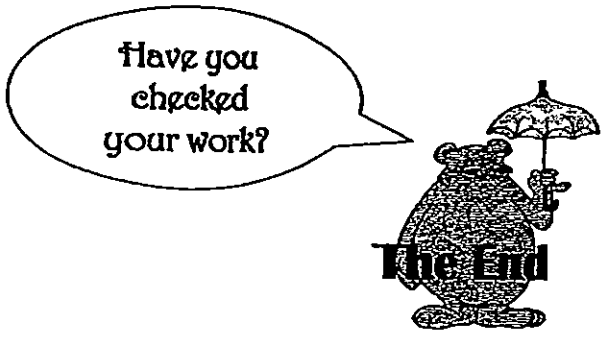

ROSYTH SCHOOL
PRIMARY 1
MATHEMATICS
TERM 2
TOPICAL TEST 1

30

Name _____ ( ) Marks

Class P1 _____ Date

Time. 30 minutes Parent s Signature _____

Read the questions carefully Answer all questions

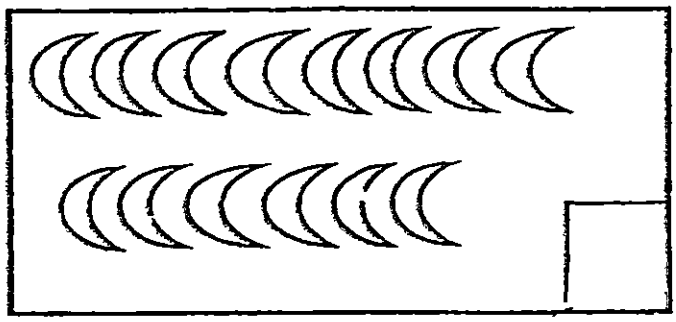

1 Count the objects below and write the number in the box provided

_____

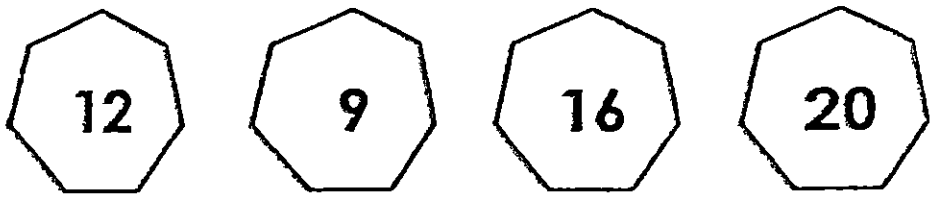

2 Arrange the numbers in order from the smallest to the greatest

_____ _____ _____ _____

(smallest)

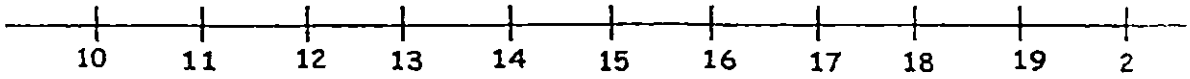

3 Fill in the blanks with the correct answer

(a) 10 + 3 = ☐

(b) 15 + ☐ = 17

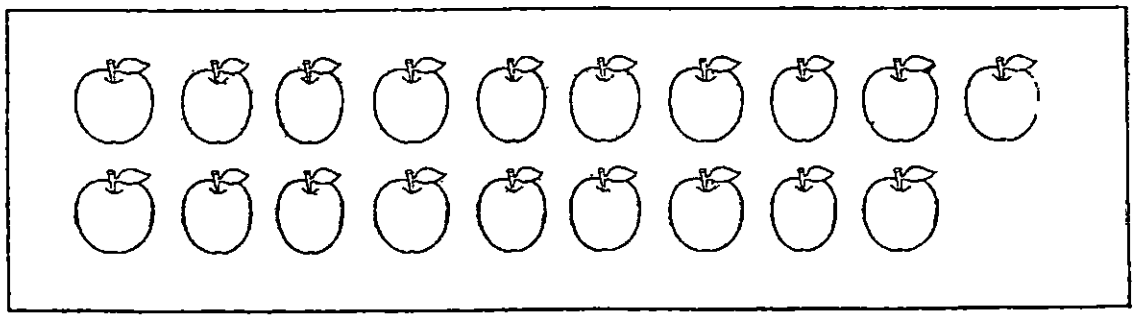

4 <u>Circle</u> a set of 10
Fill in the missing number

10 and 9 make ☐

---

5 Fill in the missing number

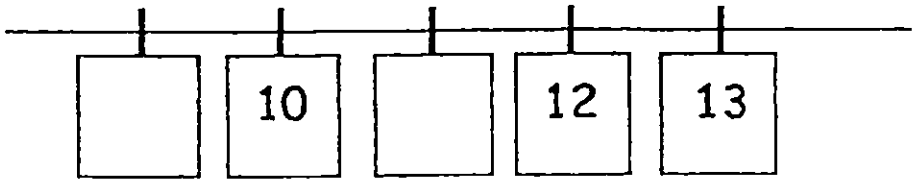

6 **Circle two** boxes that give the **same** answer

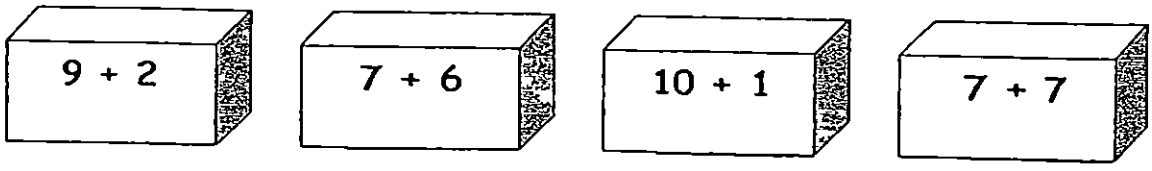

7 Write an **addition sentence** based on the picture below

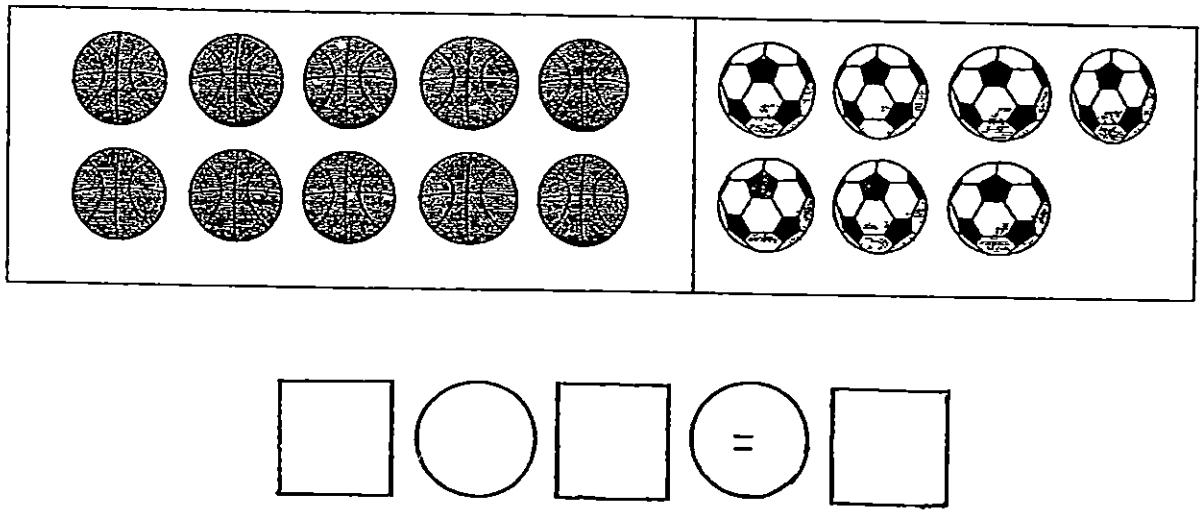

8 Study the picture below
Fill in the box provided with the correct answer

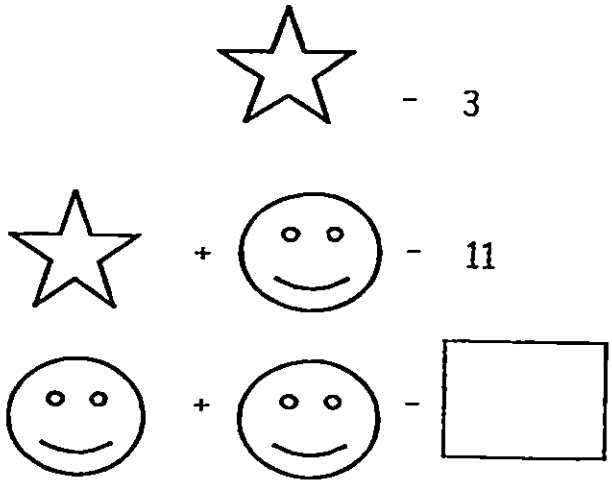

9 Write a <u>subtraction sentence</u> based on the picture below

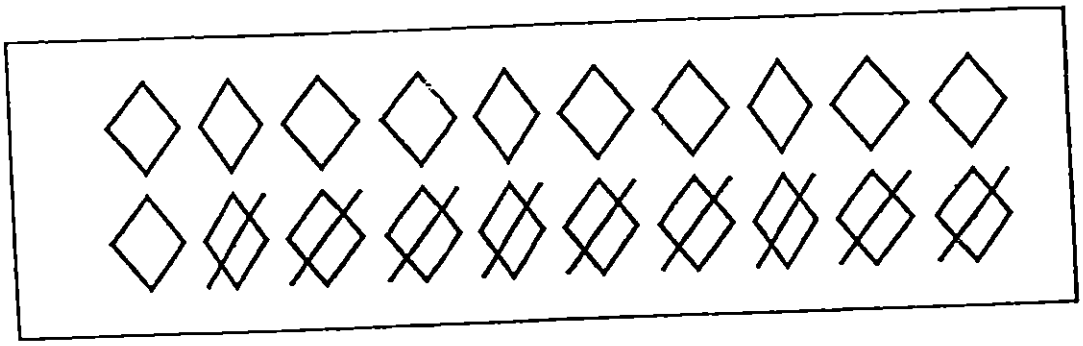

□ ○ □ = □

10 Study the subtraction sentence and complete the number bond below

18 - 5 = 13

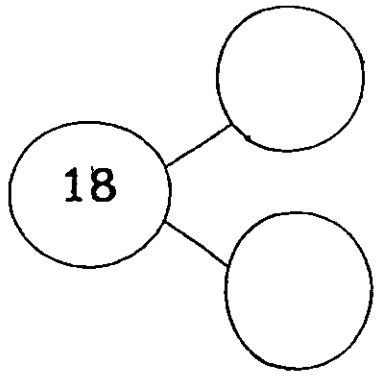

11 Circle the cupcake that has the <u>smallest</u> answer

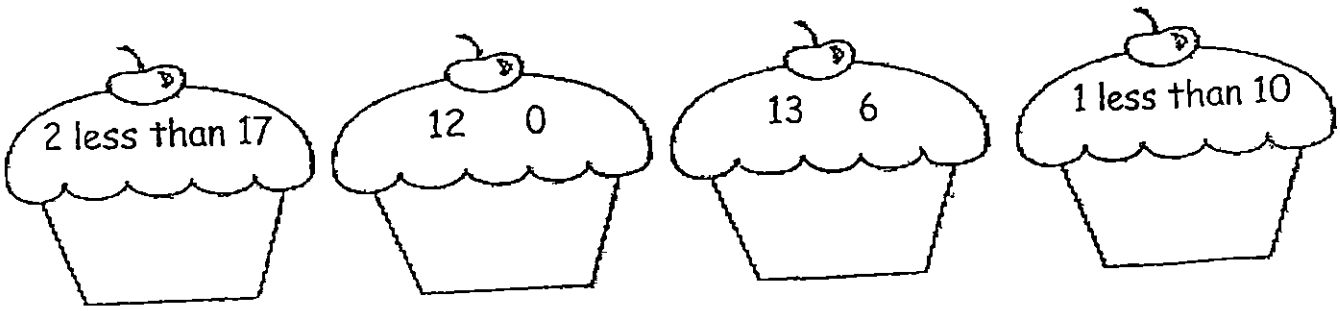

4

12 Write <u>2 subtraction sentences</u> based on the picture below

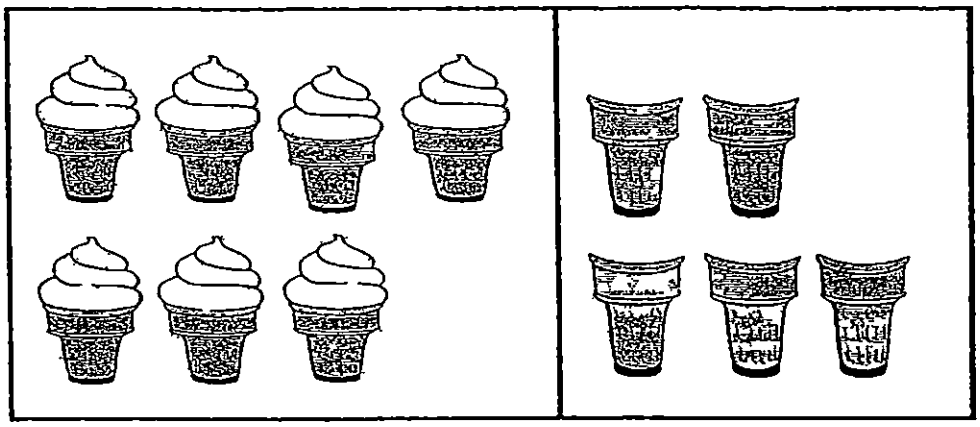

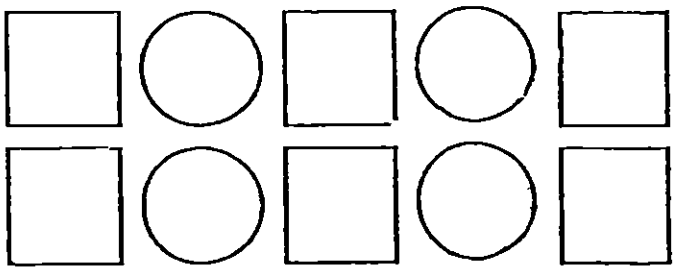

13

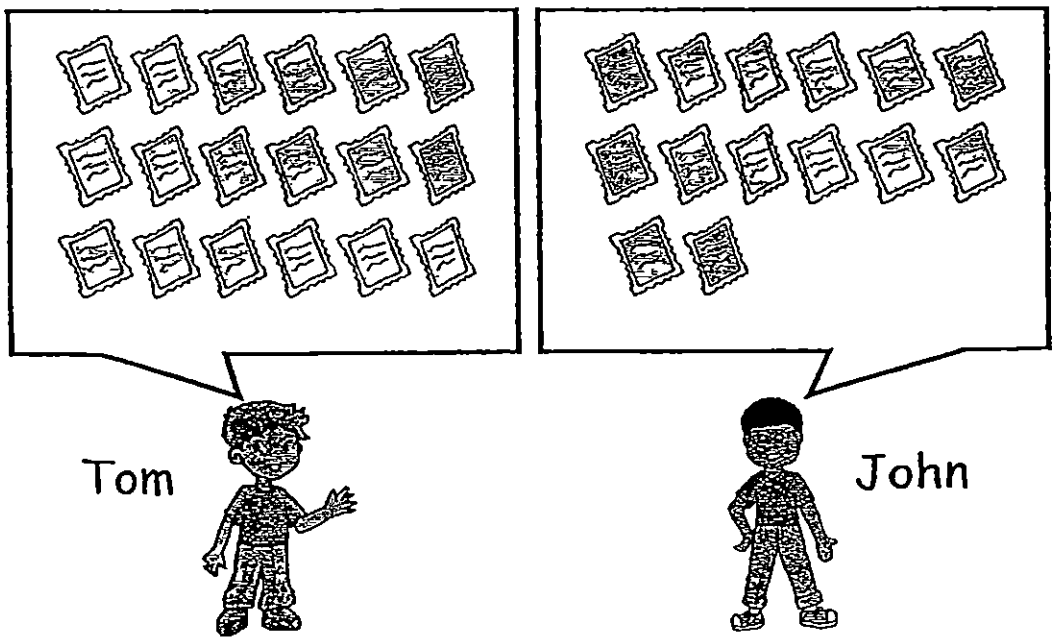

Tom needs to give ☐ stamps to John so that both of them would have the <u>same number</u> of stamps

For Questions 14 to 15 write your number sentences in the boxe provided

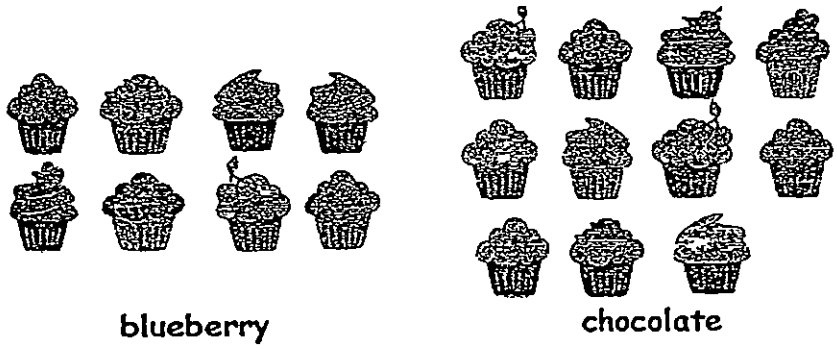

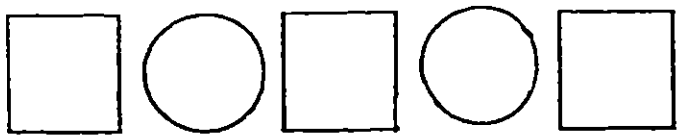

14 Mrs Tan baked 19 cupcakes

8 were blueberry cupcakes

The rest were chocolate cupcakes

How many chocolate cupcakes did she bake?

She baked 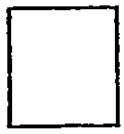 chocolate cupcakes

6

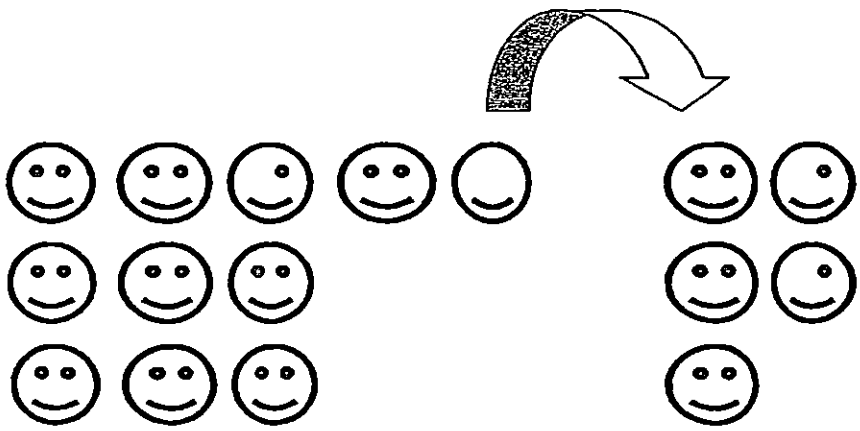

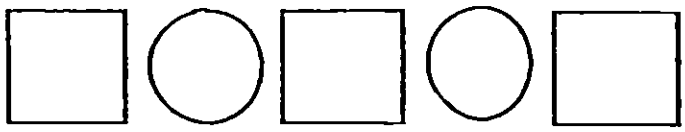

15 John had 11 stickers

His brother gave him 5 more stickers

How many stickers did John have altogether?

John had 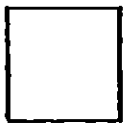 stickers altogether

END OF PAPER

ROSYTH SCHOOL
PRIMARY 1
MATHEMATICS
TERM 3
TOPICAL TEST 1

40

Name. _____ ( )

Class P1 - _____ Date.

Duration 40 minutes Parents Signature _____

Read the questions carefully Answer all questions
Write your answer in the box provided (20 x 2 = 40 marks)

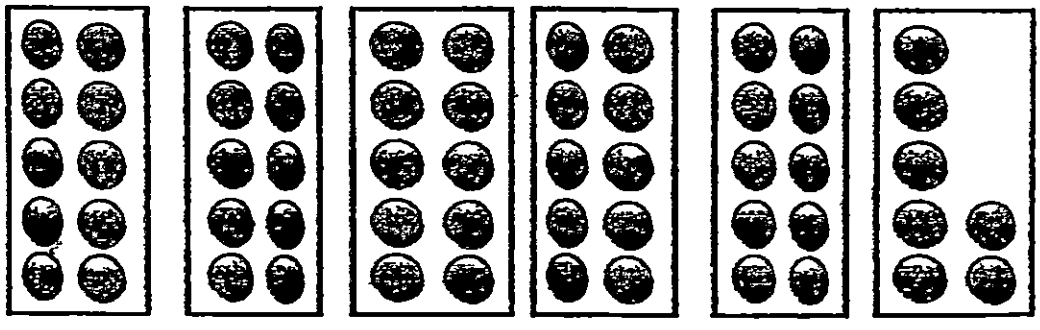

1 Count the dots Write the number and word

number

word

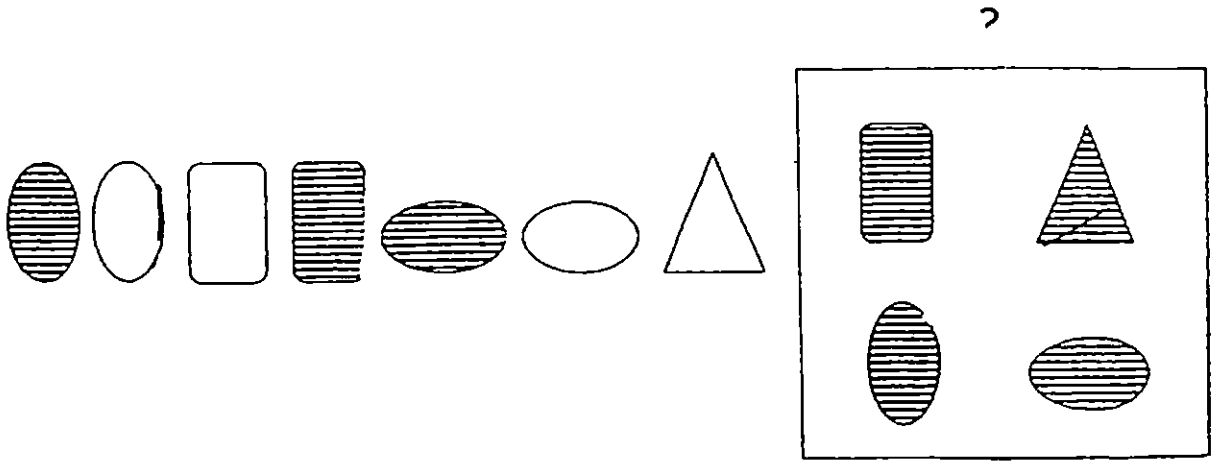

2 <u>Circle</u> the shape that comes next in the pattern below

---

3 Look at the numbers below

a) <u>Cross out</u> (X) the **greatest** number

b) <u>Circle</u> ( ) the **smallest** number

9 tens	99
89	10 tens

---

4 Complete the number pattern

80		78	77		75

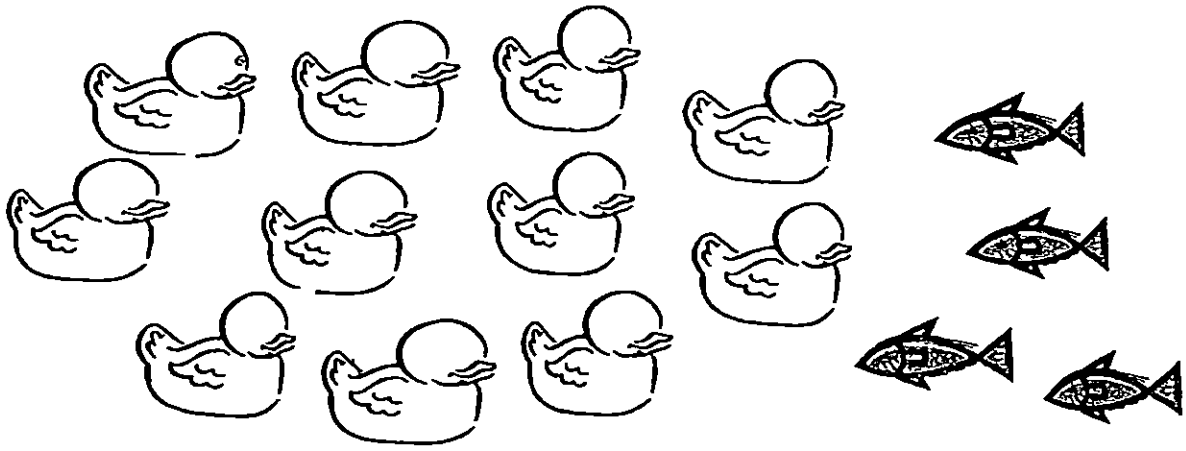

5 How many fewer fish than ducks are there?

There are ☐ fewer fish than ducks

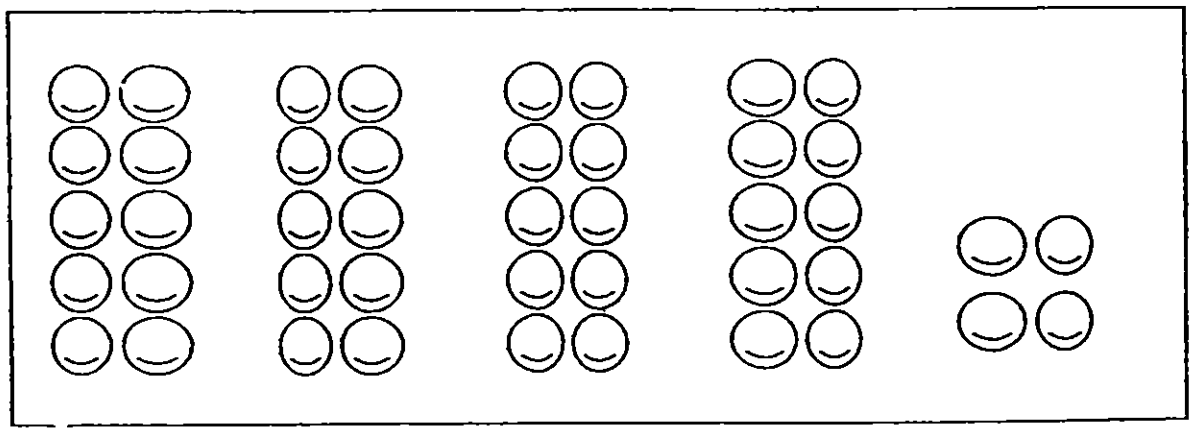

6 Circle groups of 10
Fill in the missing number

☐ tens and 4 ones make ☐

7 Complete questions (a) and (b)

a) ☐ is 2 more than 68

b) ☐ is 10 less than 75

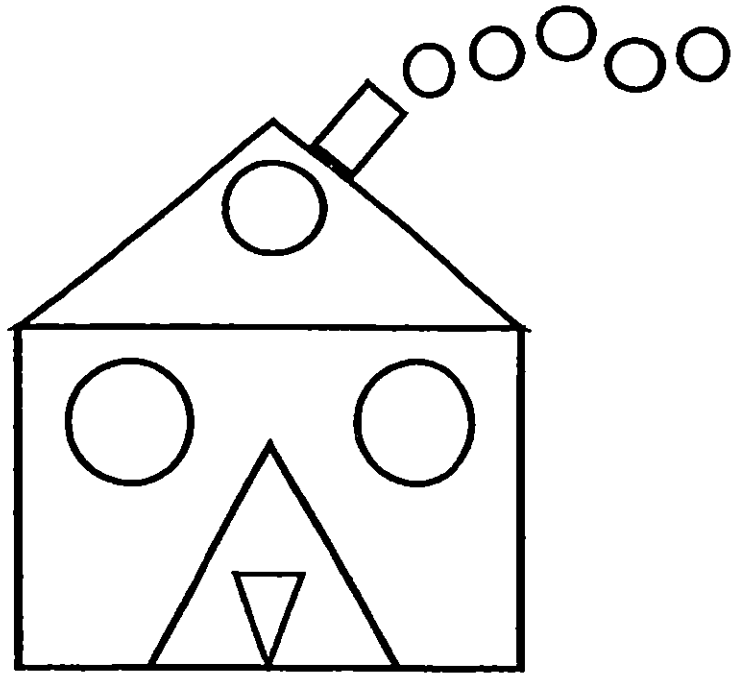

8 Look at the picture below Complete the table

Shapes	How many?
(a) Circle	
(b) Triangle	

9 Look at the picture below Fill in the correct answer

dog	
bone	

There are ☐ more dogs than bones

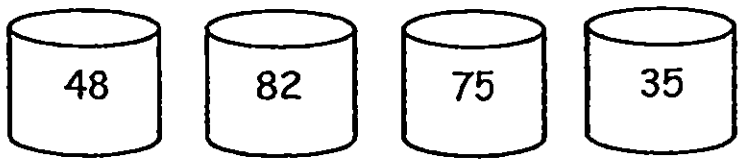

10 Arrange the numbers below from the **smallest to the greatest**

☐ ☐ ☐ ☐

smallest

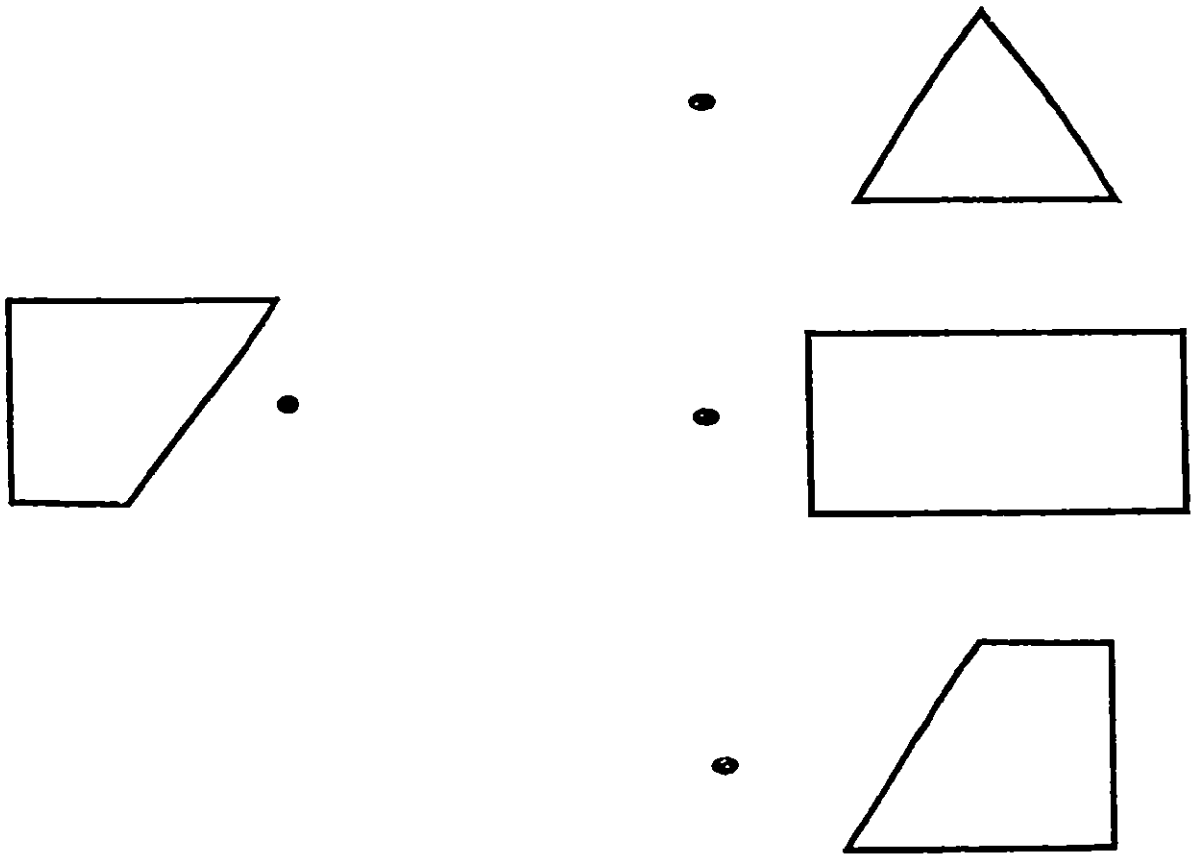

11 Match 2 pieces to form a rectangle

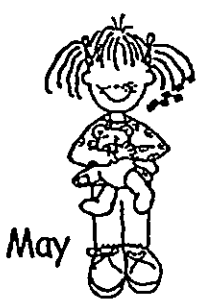

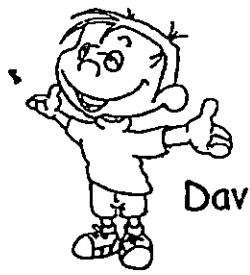

12 How many more sweets does May have than David?

I have 18 sweets

I have 7 sweets

□ ○ □ = □

May has □ more sweets than David

13 Look at the number cards below and answer the questions

7	6	2	8

a) The **smallest** number formed using 2 cards is ☐

b) The **greatest** number formed using 2 cards is ☐

---

14 Fill in the missing numbers

a) 1 **less than** 90 is ☐

b) 1 ten **more than** 50 is ☐

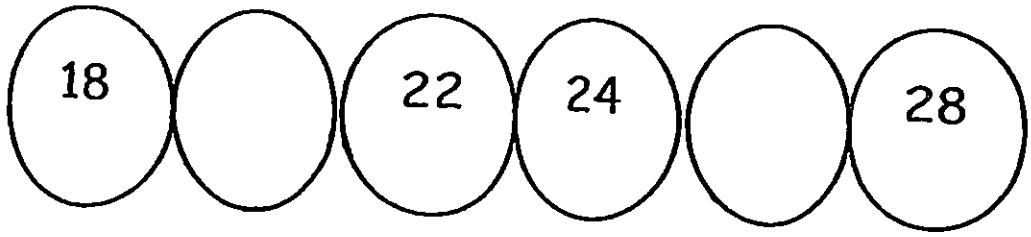

15 Complete the number pattern below

16 Look at the shapes in Set A

Set A

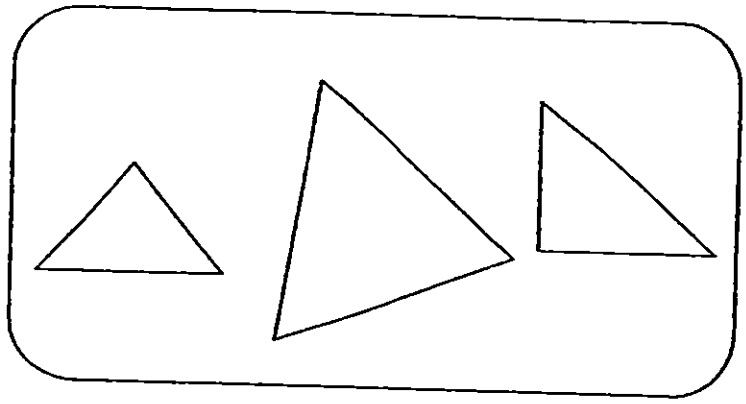

<u>Circle</u> 2 shapes which belong to Set A

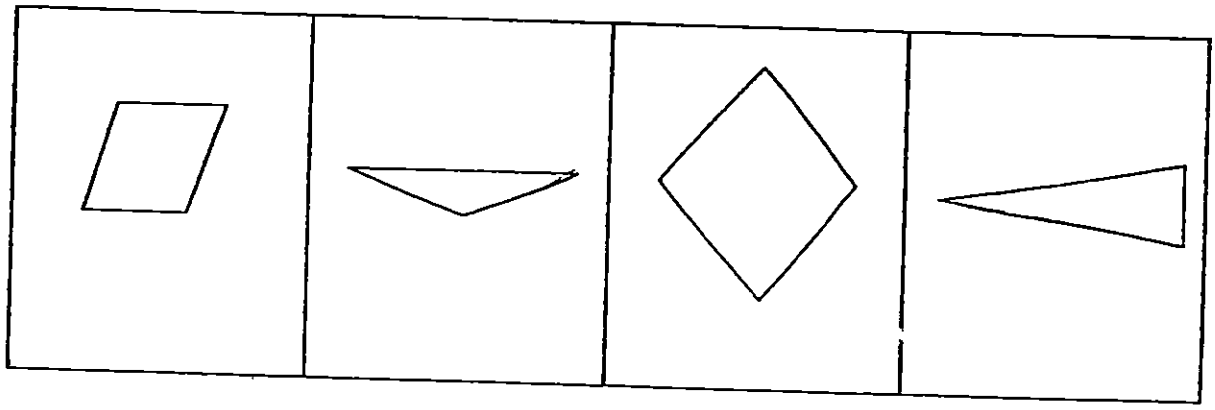

Look at the pictures below and answer Questions 17 and 18

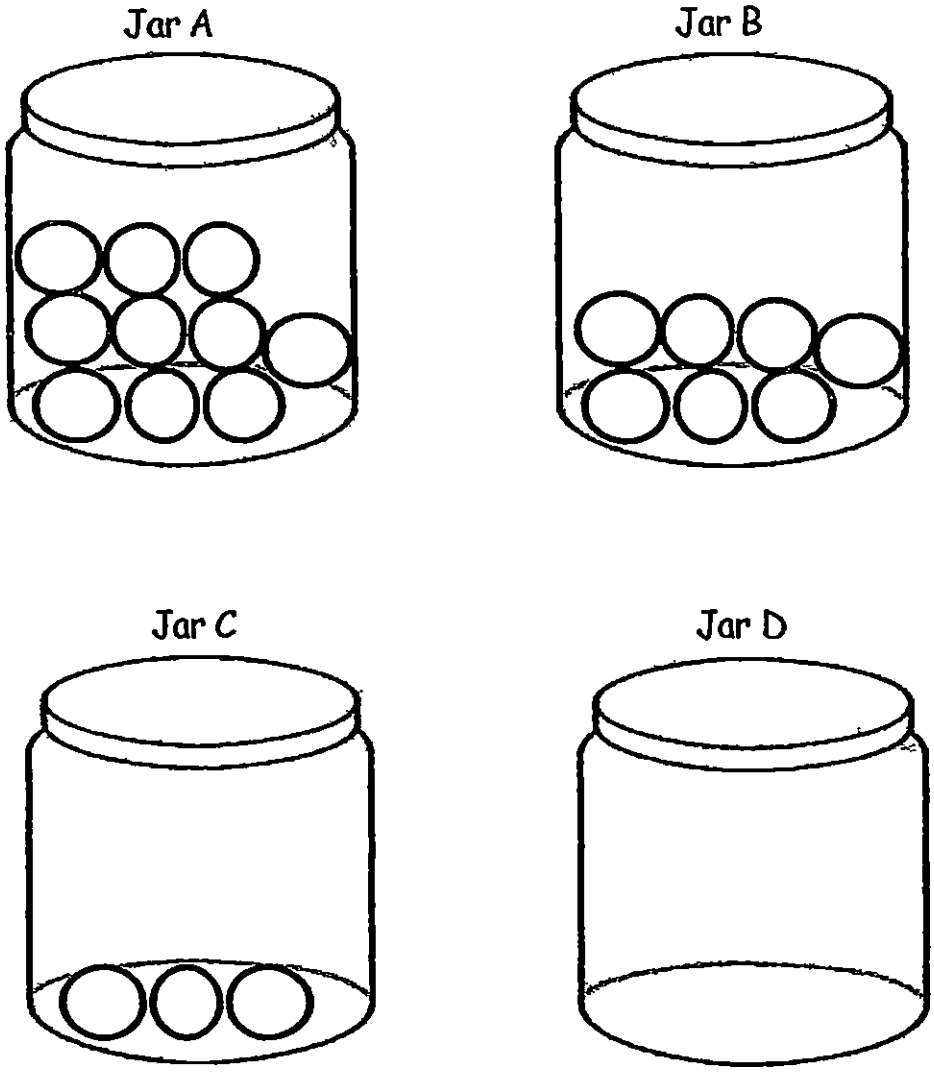

17 There are 4 **more** beads in Jar ☐ than in Jar C

18 There are 6 **fewer** beads in Jar D than in Jar A
<u>Draw</u> the beads in **Jar D**

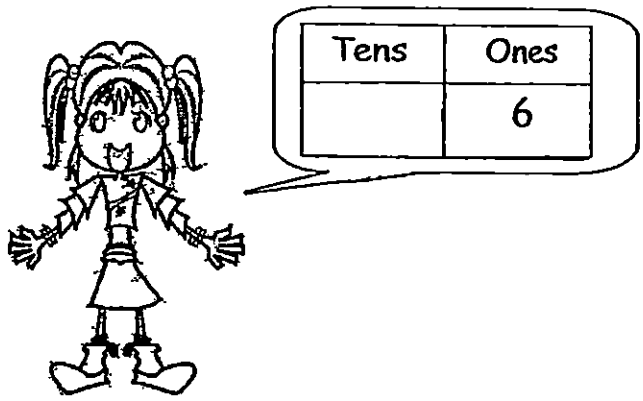

19 Sally is thinking of a 2 digit number
The tens digit is **1 more than** the ones digit
The ones digit is 6

The 2 digit number is ☐

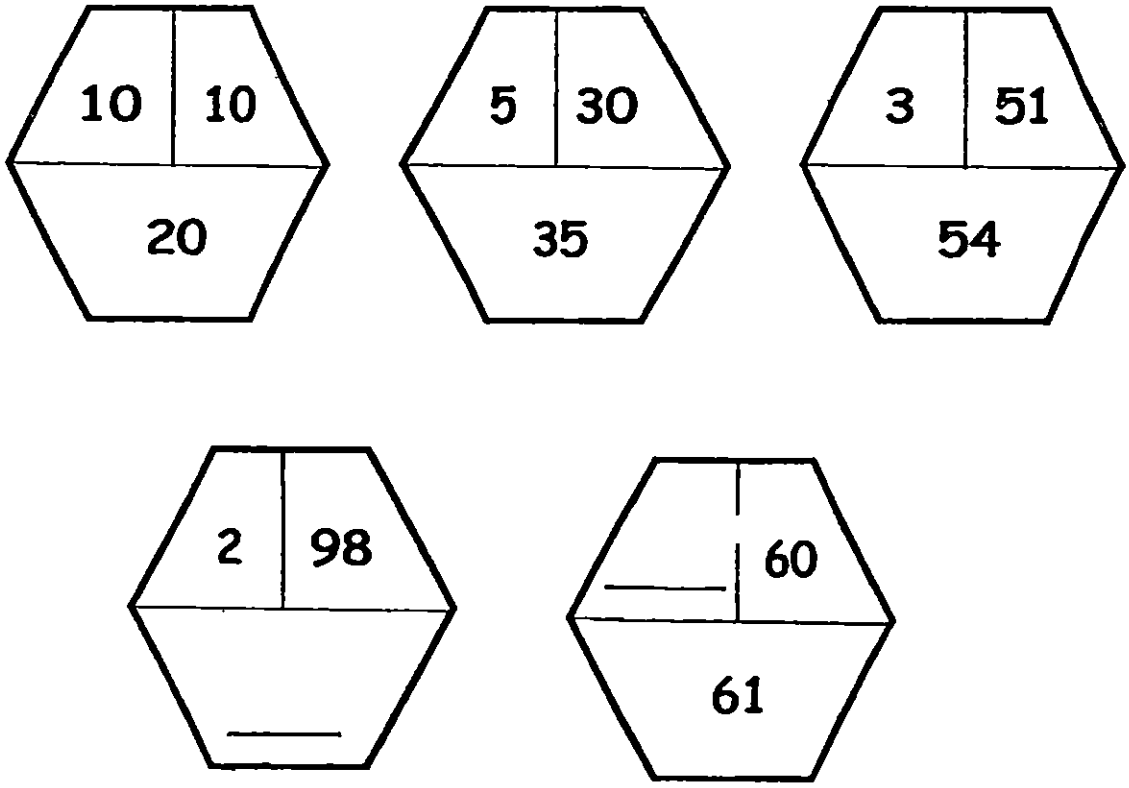

20 Study the pattern below Fill in the missing numbers

-- THE END --

Primary School Test Paper Singapore
Save Your Money, Save Your Time, No More Worries
Powered by www.testpaper.biz

EXAM PAPER
SCHOOL **ROSYTH SCHOOL**
SUBJECT **PRIMARY 1 MATHEMMATICS**

TERM **CA1** (TEST 1)

1 Five – 5
Seven – 7
2 9 7
3 Greater than
4 9
5

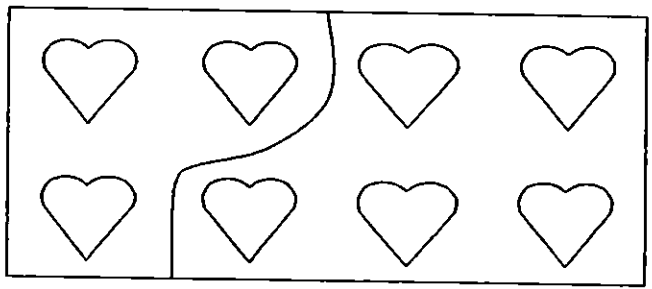

6

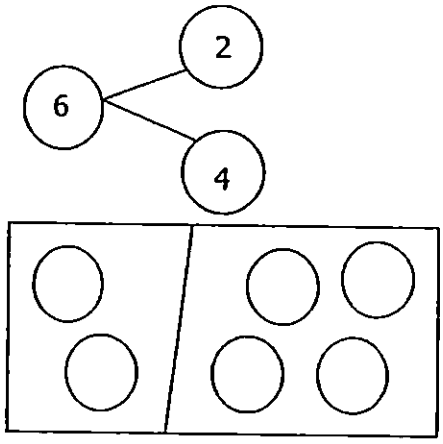

7 7

Get PSJ Private Tutor to Guide you through Exams Now!
Contact www.privatetutor.com.sg

8 5
9

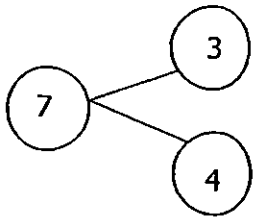

10

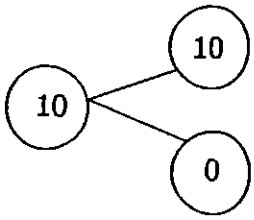

Primary School Test Paper Singapore
Save Your Money, Save Your Time, No More Worries
Powered by www.testpaper.biz

EXAM PAPER

SCHOOL **ROSYTH SCHOOL**

SUBJECT **PRIMARY 1 MATHEMMATICS**

TERM **CA1**

1 5 + 4 = 9

2 1 + 6 = 7

6 + 1 = 7

3

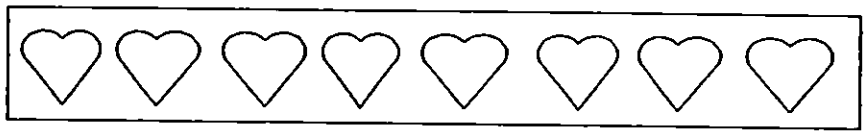

8

4 (a) 2 + 3 = 5

(b) 6 + 2 = 8

5 3 + 4 = 7

6 5 + 4 = 9

7 7 10

8 4 – 1 = 3

9 10 – 2 = 8

10 (a) 4 – 3 = 1

(b) 8 – 0 = 8

11 6 – 1 = 5

6 – 5 = 1

12 3 6

13 9 – 1 = 8

10 – 3 = 7

14 6

15 9 6

2

Get PSJ Private Tutor to Guide you through Exams Now!
Contact www.privatetutor.com.sg

Primary School Test Paper Singapore
Save Your Money, Save Your Time, No More Worries
Powered by www.testpaper.biz

EXAM PAPER

SCHOOL ROSYTH SCHOOL
SUBJECT PRIMARY 1 MATHEMMATICS

TERM TERM 2 TEST 1 - SA1

1 14
2 9 12 16 20
3 (a) 13
(b) 2
4

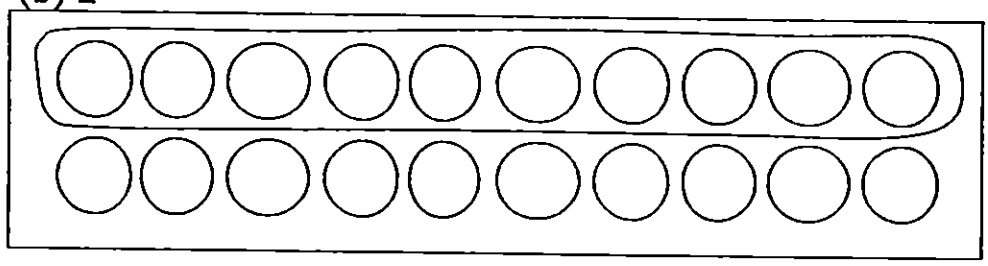

9

5 9 11
6

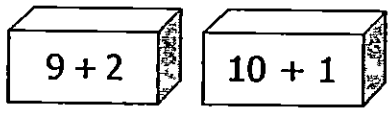

7 10 + 7 = 17
8 16
9 20 − 9 = 11
10

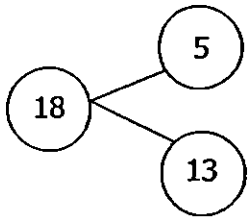

Get PSJ Private Tutor to Guide you through Exams Now!
Contact www.privatetutor.com.sg

11 $3 - 6$
12 $13 - 7 = 5$
$12 - 5 = 7$
13 2
14 $19 - 8 = 11$
15 $11 + 5 = 16$

Primary School Test Paper Singapore
Save Your Money, Save Your Time, No More Worries
Powered by www.testpaper.biz

EXAM PAPER
SCHOOL **ROSYTH SCHOOL**
SUBJECT **PRIMARY 1 MATHEMMATICS**

TERM **CA2 (TERM 3 TEST 1)**

1 57 fifty seven
2 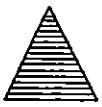
3 89 10 cents

4 79 76
5 7
6 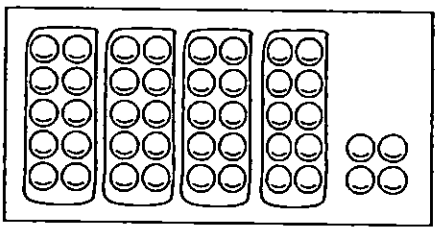

4 44
7 (a) 70
(b) 65
8 (a) 8
(b) 3
9 5
10 35 48 75 82
11 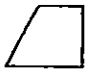
12 18 − 7 = 11

Get PSJ Private Tutor to Guide you through Exams Now!
Contact www.privatetutor.com.sg

13 (a) 26
(b) 87
14 (a) 89
(b) 60
15 20 26
16

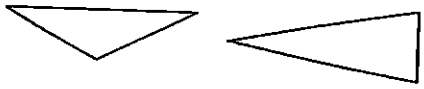

17 B
18

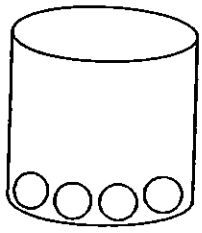

19 76
20 100 1

5