Nan Hua Primary School
Primary 1 Mathematics Worksheet
Revision Worksheet 1

Name _____ ( ) Class Primary 1 ( )

Date _____ Marks ___/30

Section A (12 x 1 mark)

1 Write in word

18	

2 **Colour** the shape which is the **same** size as the shaded one

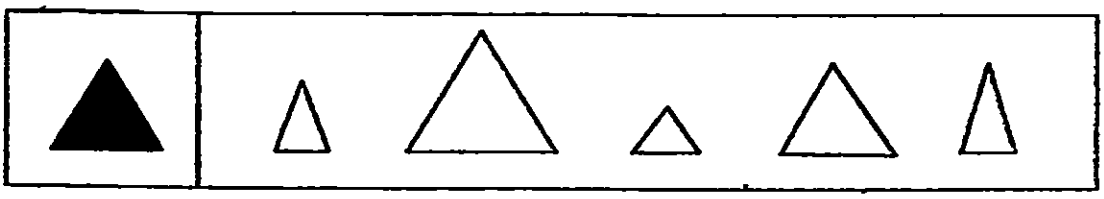

3 **Tick (√)** the boxes that have more than 6 stars

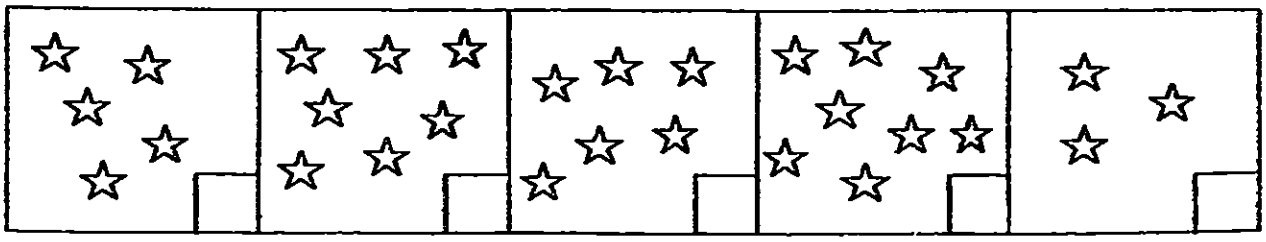

4 **Match** the ordinal numbers to the correct rabbit

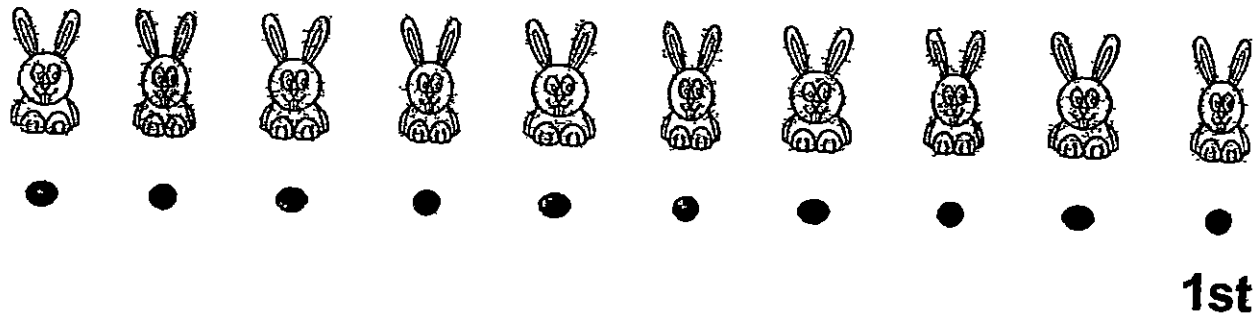

fifth

ninth

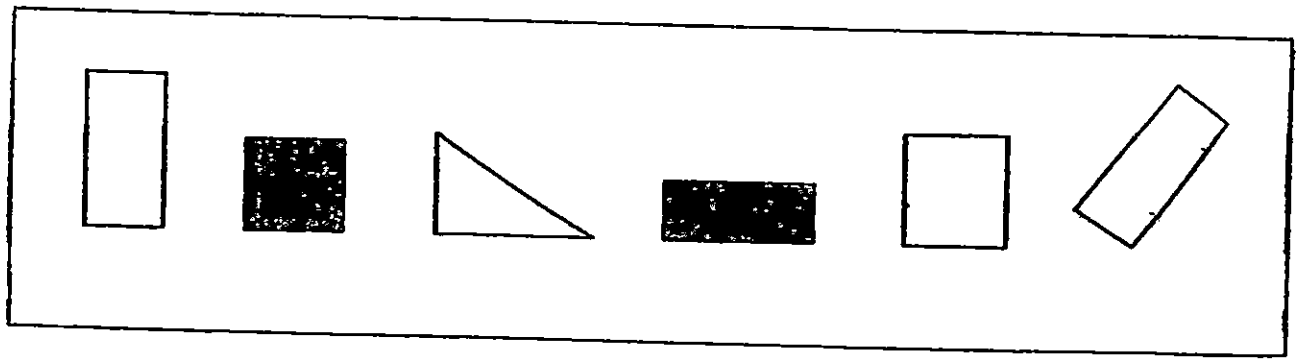

5 **One** shape does not belong to the group

Circle the shape

For questions 6 to 10 fill in the blanks

6

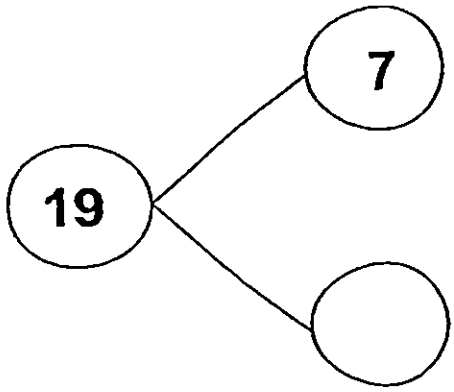

7 16 comes just before _____

8 14 is 5 more than _____

9 _____ is 6 less than 17

10 15 ☐ = 7

11 **Colour** the **two** balloons that make 20

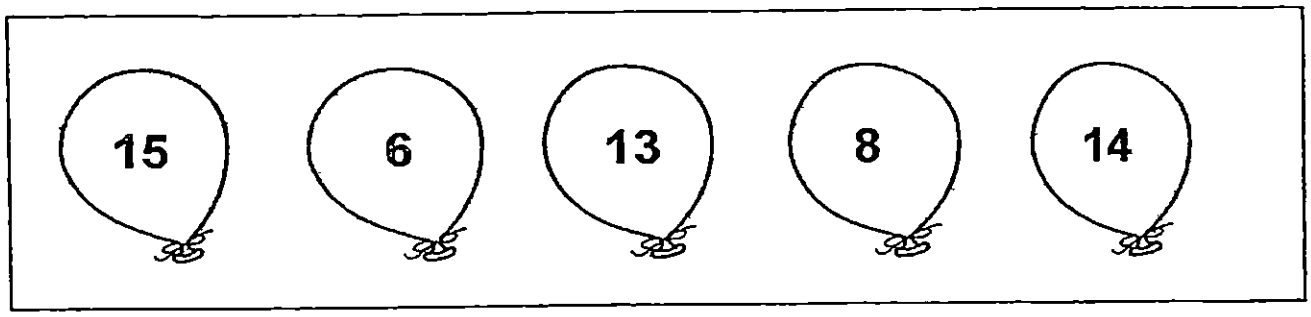

12 Draw the shape that comes next in the pattern

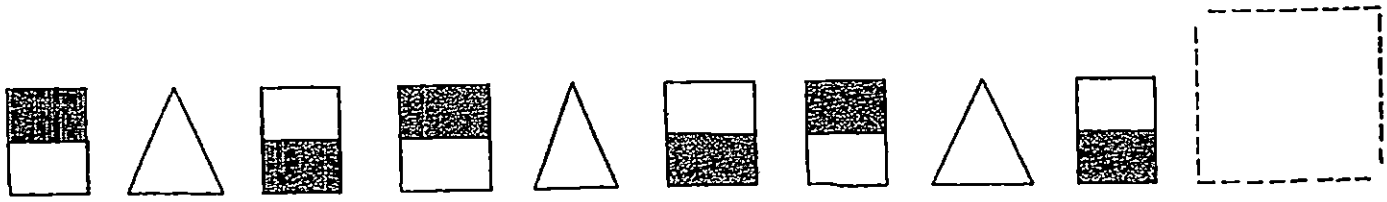

Section B (7 x 2 marks)

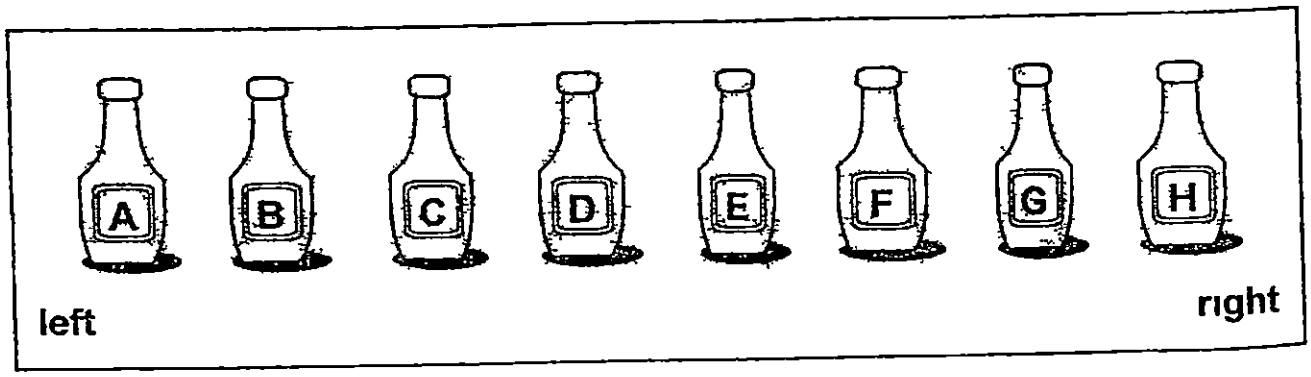

13 Look at the diagram below and fill in the blanks

a) Bottle _____ is 7th from the right

b) Bottle C is _____ from the left

4

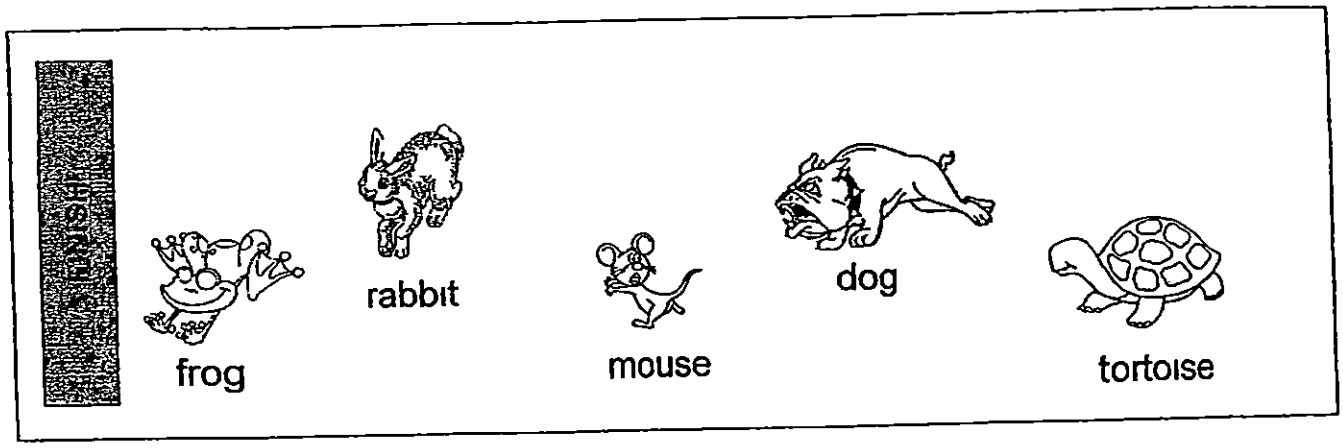

14 Look at the diagram below and fill in the blanks

a) The _____ is **after** the rabbit

b) The _____ is **between** the mouse and the last animal

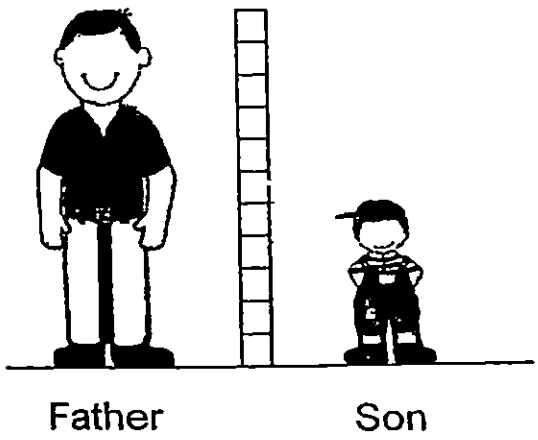

15 Look at the diagram below and fill in the blanks

Each ☐ stands for 1 unit

a) The son is about _____ units tall

b) The father is about _____ units **taller** than the son

16a)

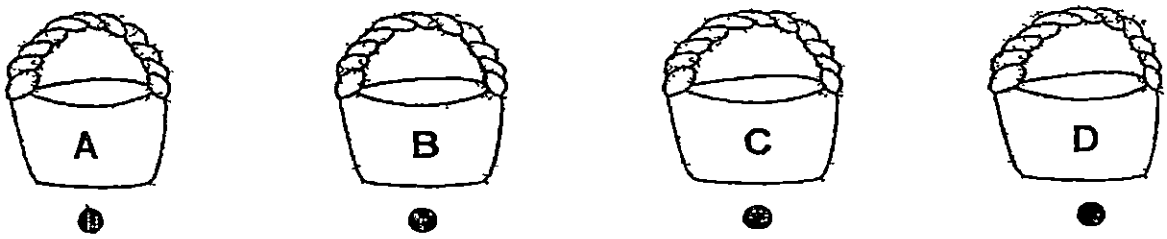

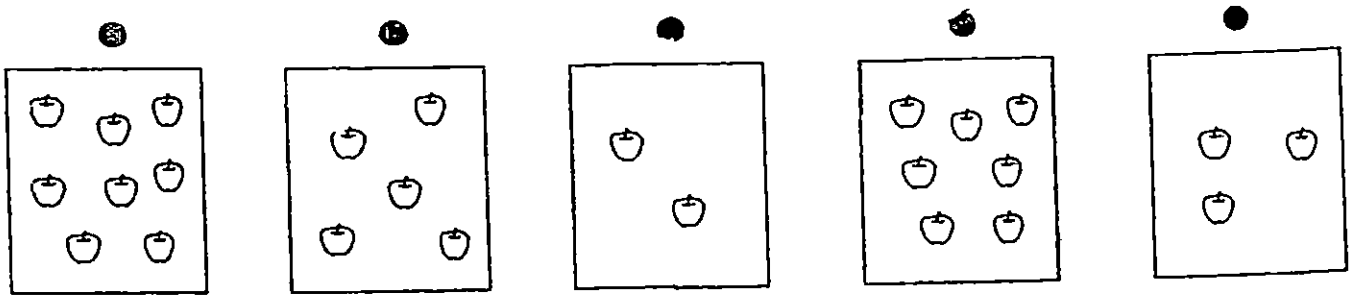

Draw lines to match each basket to the correct number of apples

Basket A has 5 apples

Basket B has **2 more** apples than Basket A

Basket C has **3 fewer** apples than Basket A

b) Basket D has the **same** number of apples as Basket A

Draw the number of apples in Basket D in the box below

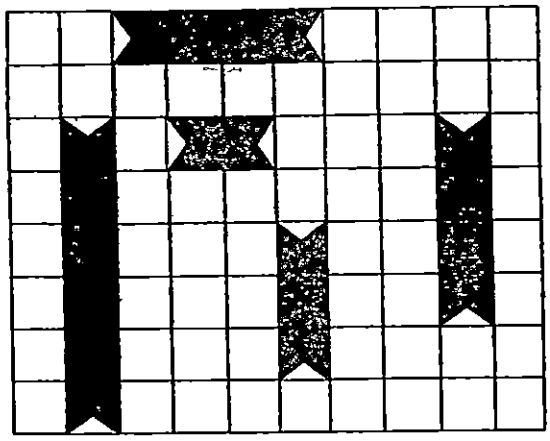

17 Look at the diagram below and fill in the blanks

Each ☐ stands for 1 unit.

a) Ribbon B is _____ units long

b) Ribbon _____ is **as long as** Ribbon _____

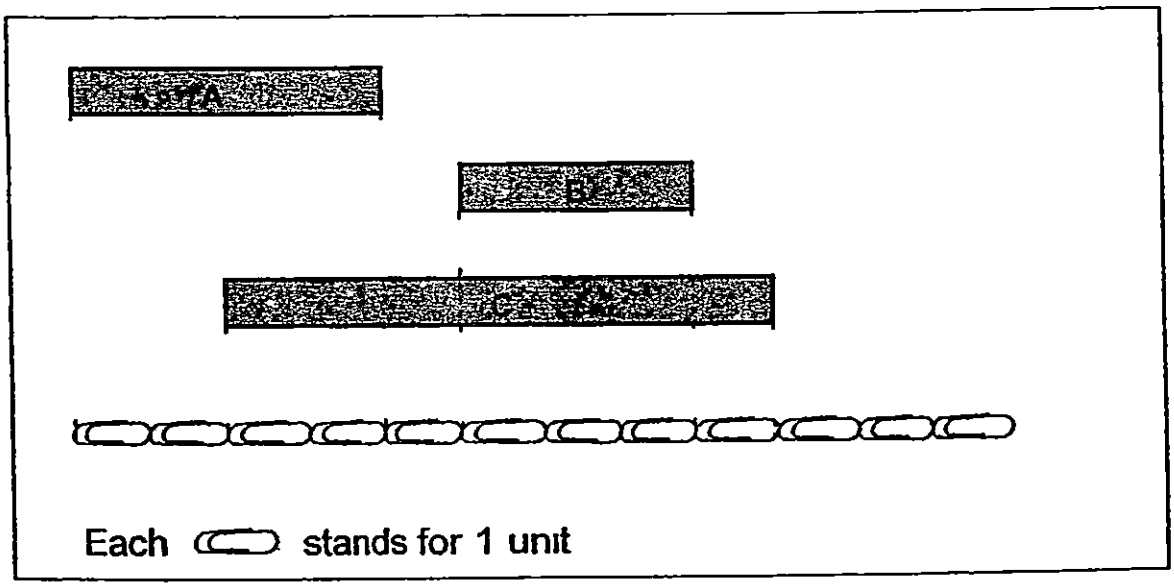

18 Look and the diagram below

Arrange **Papers A B and C** from the **longest to the shortest**

☐ ☐ ☐

longest

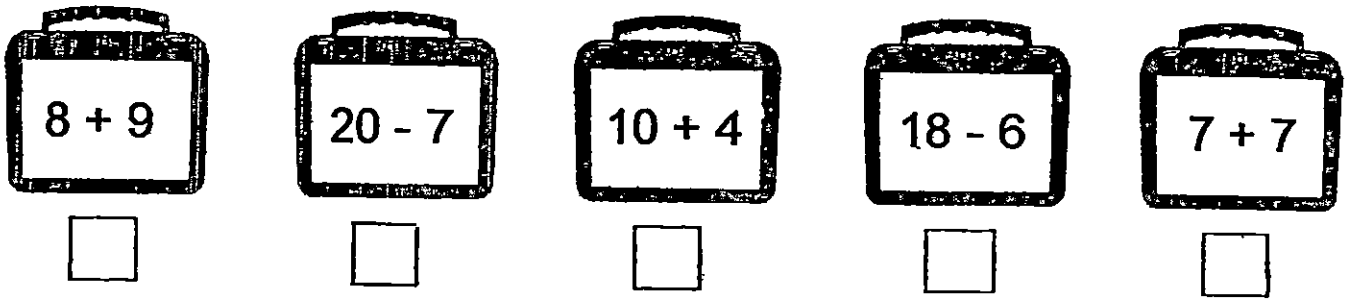

19 **Tick** the box(es) with answer(s) **smaller than 14**

Section C (1 x 4 marks)

Read the following story sum carefully
Complete the number equation and answer statement

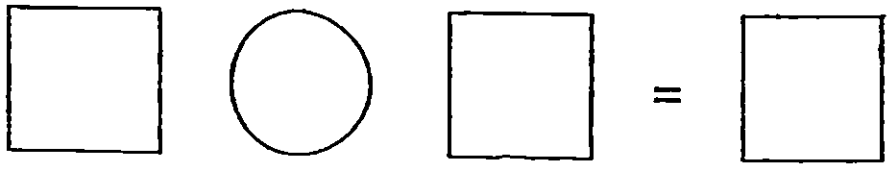

20 There are 20 fish in a fish tank

Mr Lim takes 7 fish out of the tank

How many fish are there in the tank now?

There are _____ fish in the tank now

End of paper

Nan Hua Primary School
Primary 1 Mathematics Worksheet
Revision Worksheet 2

Name _____ ( ) Class Primary 1)

Date _____ Marks ___/30

Section A (6 × 1 mark)

1 Fill in the blanks

a) 26 + 11 = _____

b) 24 + 18 = _____

c) 47 + 29 = _____

d) 65 – 13 = _____

e) 83 – 35 = _____

f) 90 – 36 = _____

Section B (2 × 2 marks)

2 Fill in the blanks

a) 2 + 8 + 4 = _____

b) 9 + 3 + 7 = _____

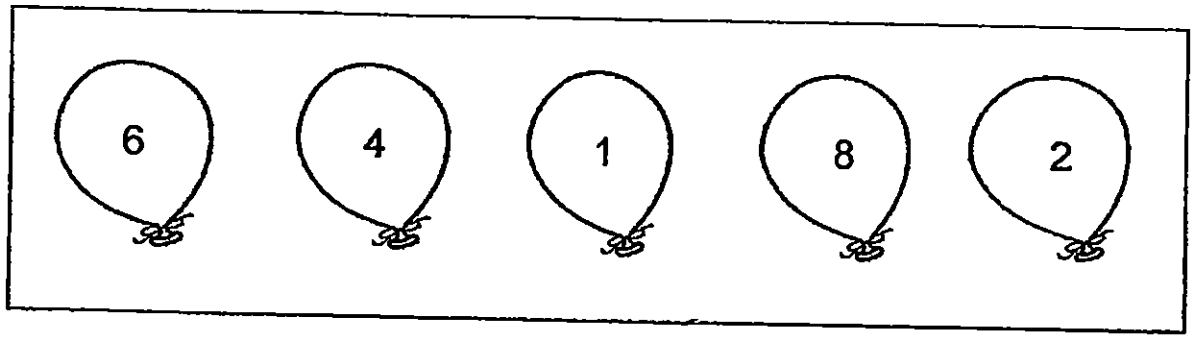

3 **Colour** the **3 balloons** that make **15**

Section C (4 × 1 mark)

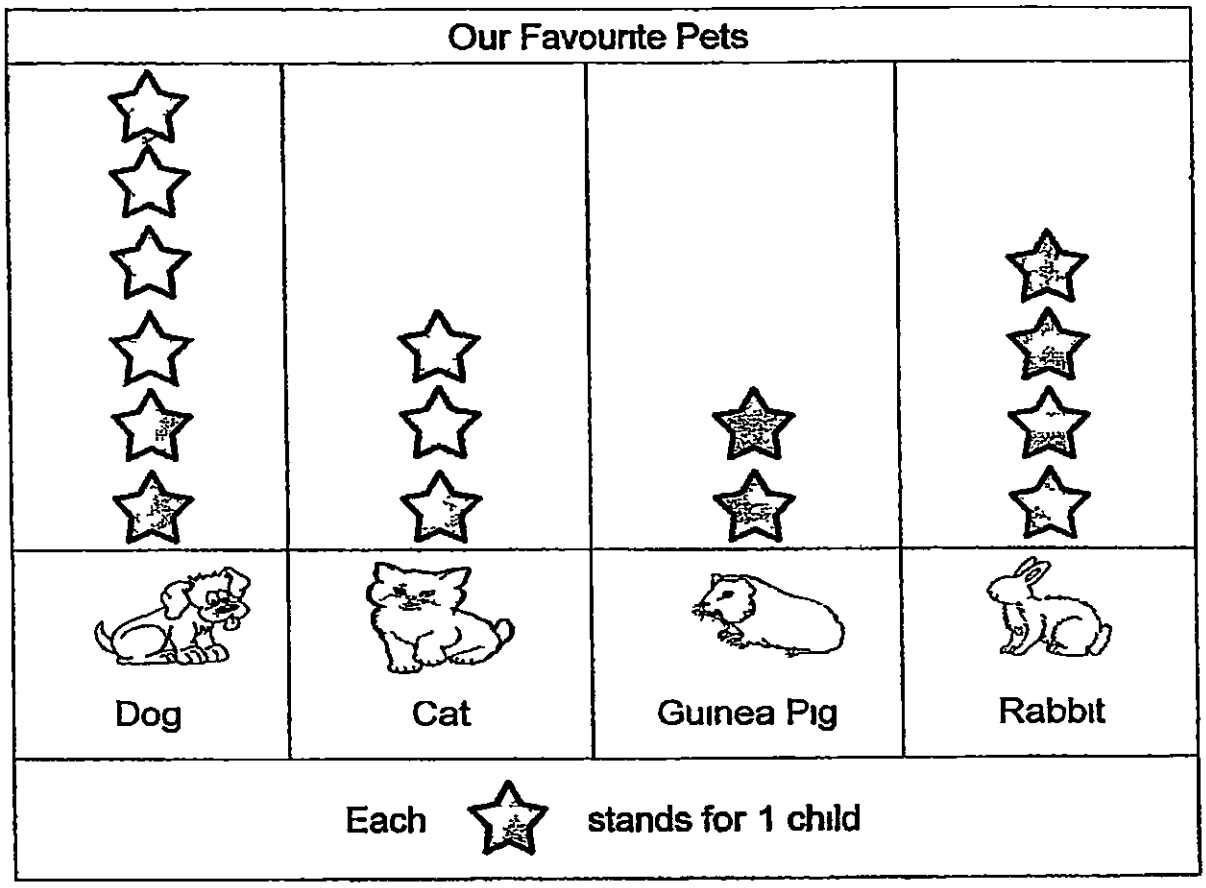

4 The picture graph below shows the favourite pets of a group of children

Study the picture graph carefully and answer questions 4a-4d

a) The pet that is liked by **most** children is the _____

b) _____children like cats

c) There are _____**fewer** children who like guinea pigs than rabbits

d) _____more children like dogs than cats

Section D (2 × 1 mark)

5 Write the amount of money in each set

Set A

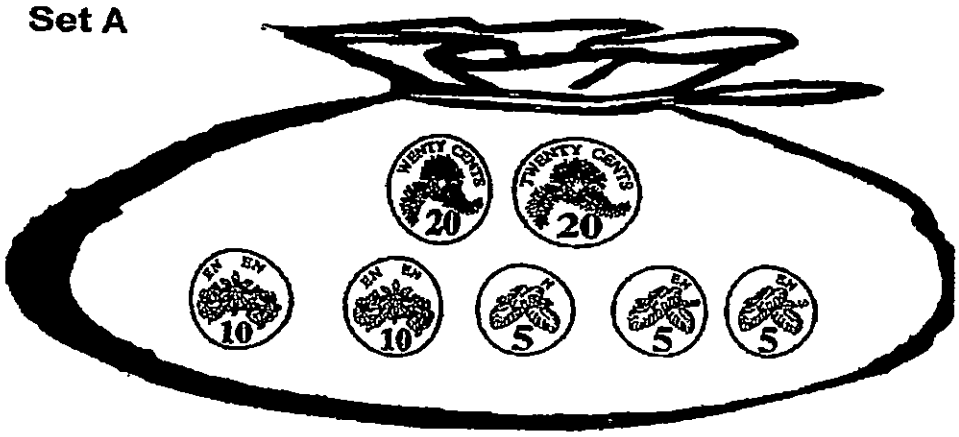

= ☐

Set B

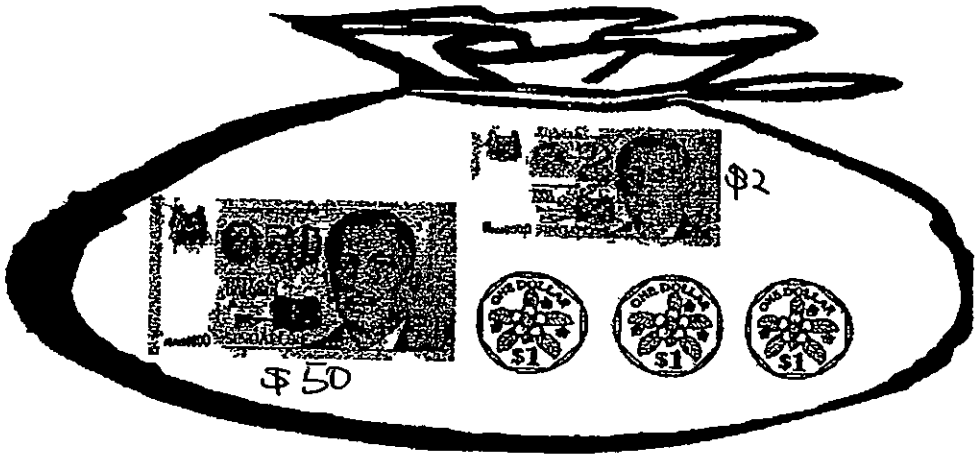

= $ ☐

Section E (3 × 2 marks)

6a)

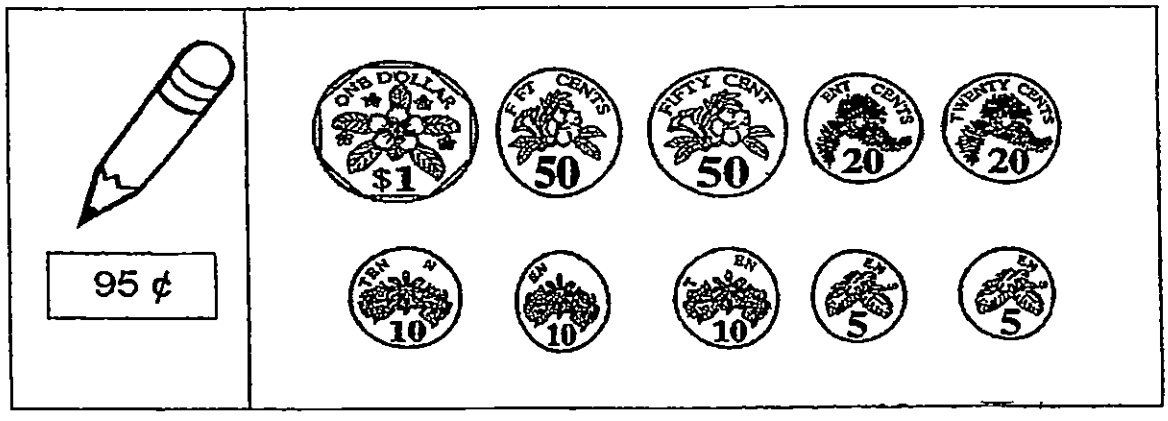

Circle the coins needed to buy the pencil

b)

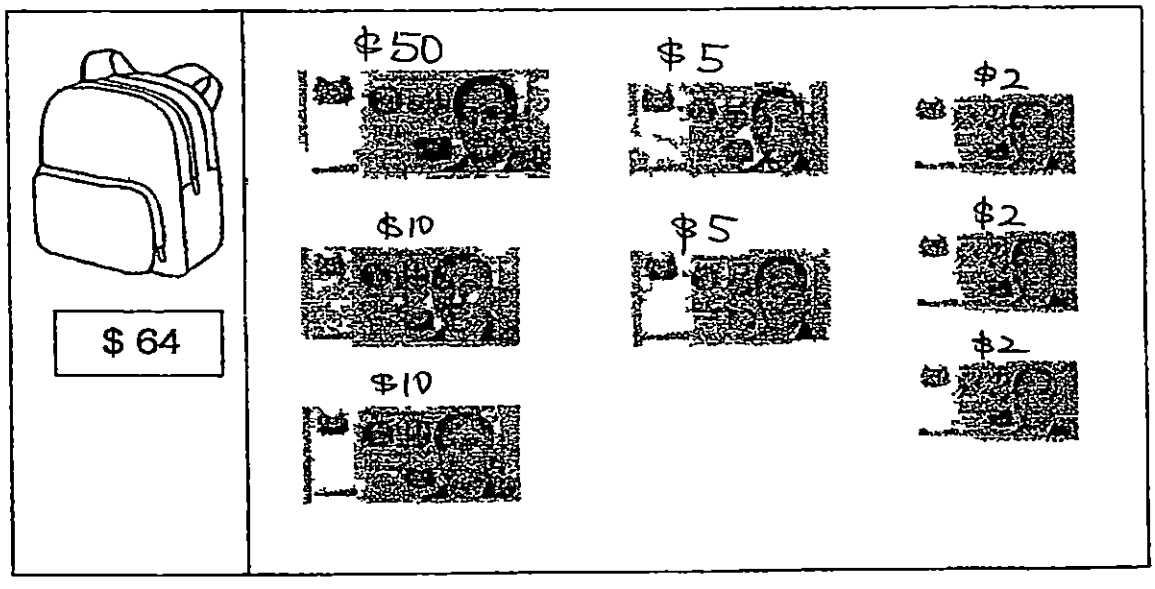

Circle the notes needed to buy the bag

c)

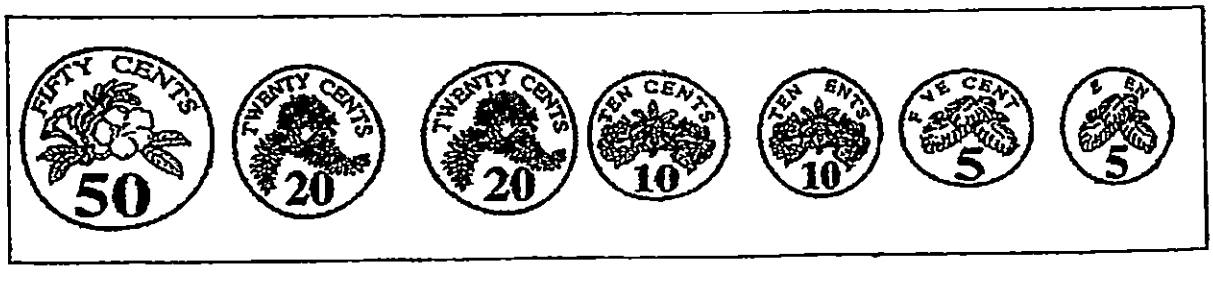

Circle only **4 coins** to make **50 ¢**

Section F (2 × 4 marks)

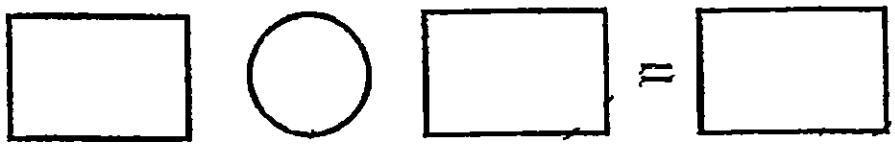

7 Read the following story sums carefully Complete the number equations and answer statements

Ali has 48 sweets

Nora has 17 **more** sweets than Ali

How many sweets does Nora have?

Nora has _____ sweets

8

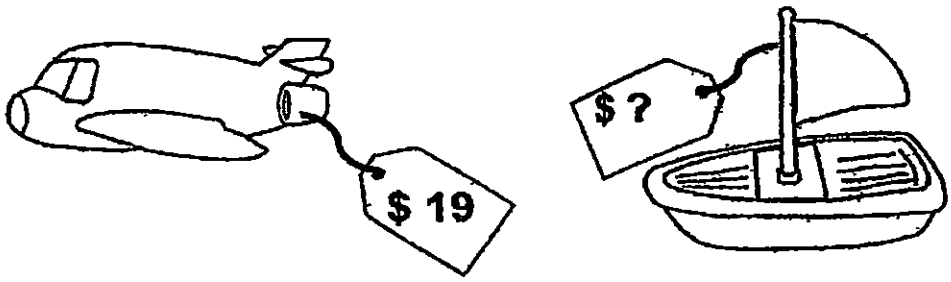

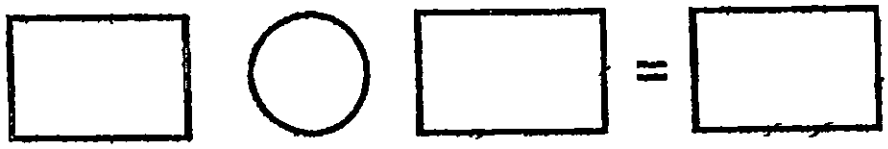

Benjamin bought 2 toys from ABC shop

He paid $42 in all

What was the cost of the toy boat?

The cost of the toy boat is $ _____

End of paper

Primary School Test Paper Singapore
Save Your Money, Save Your Time, No More Worries
Powered by www.testpaper.biz

EXAM PAPER

SCHOOL NAN HUA PRIMARY SCHOOL
SUBJECT PRIMARY 1 MATHEMATICS

TERM TEST 1 (Revision Worksheet 1)

Section A

Q1) eighteen

Q2)

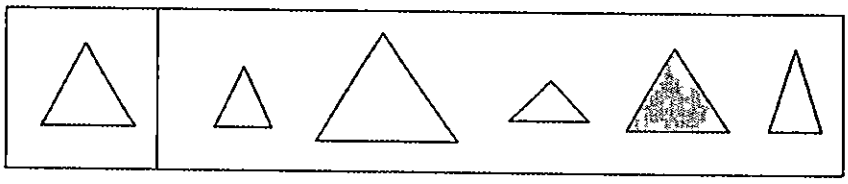

Q3)

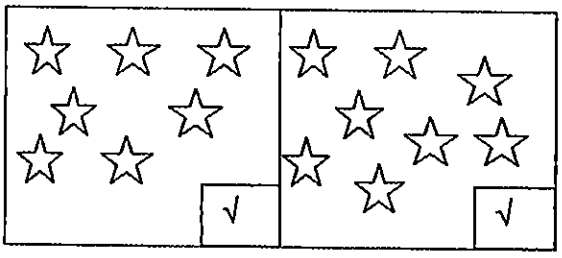

Q4)

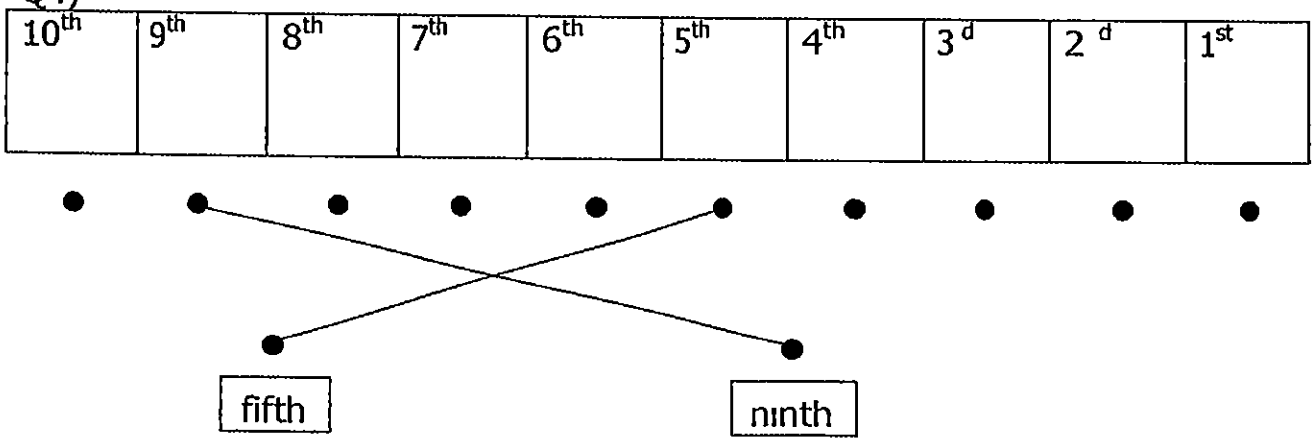

Get PSJ Private Tutor to Guide you through Exams Now!
Contact www.privatetutor.com.sg

Q5) 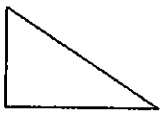

Q6) 12
Q7) 17
Q8) 9
Q9) 11
Q10) 8
Q11) 6 14
Q12) 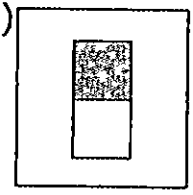

Section B
Q13) a) B
b) third
Q14) a) mouse
b) dog
Q15) a) 5
b) 6
Q16) a)

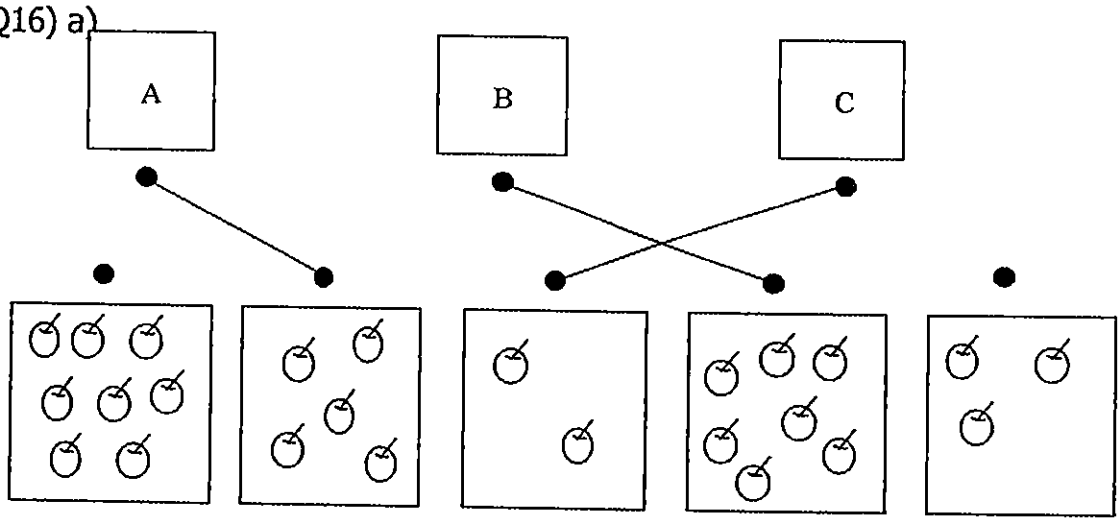

b) 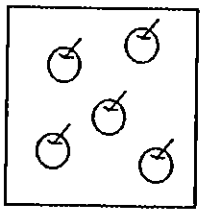

Q17) a) 6
b) A E
Q18) C A B
Q19) 20 – 7 18 – 6

Section C
Q20) 20 – 7 = 13 fishes

Primary School Test Paper Singapore
Save Your Money, Save Your Time, No More Worries
Powered by www.testpaper.biz

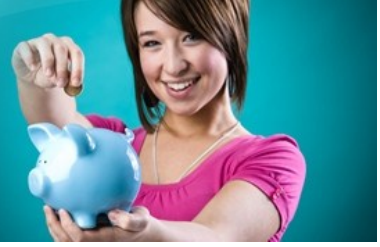

EXAM PAPER
SCHOOL NAN HUA PRIMARY SCHOOL
SUBJECT PRIMARY 1 MATHEMATICS

TERM TEST 2 (Revision Worksheet 2)

Section A
Q1) a) 37
b) 42
c) 76
d) 52
e) 48
f) 54

Section B
Q2) a) 14
b) 19
Q3) 6 1 8

Section C
Q4) a) dog
b) 3
c) 2
d) 3

Section D
Q5) set A 75¢
Set B $55

Section E
Q6) a) 1 x 50¢ 2 x 20¢ 1 x 5¢
b) 1 x $50 1 x $10 2 x $10
c) 2 x 20¢ 2 x 5¢

Section F
Q7) 48 + 17 = 65 sweets

Q8) 42 – 19 = $23

Get PSJ Private Tutor to Guide you through Exams Now!
Contact www.privatetutor.com.sg