ANGLO-CHINESE JUNIOR COLLEGE
JC 2 Preliminary Examinations 2018

GEOGRAPHY **9751/02**
Higher 2

Paper 2 Data Response Questions

Time: 3 hours **24 August 2018 (Friday)**

READ THESE INSTRUCTIONS FIRST
Write your Centre number, index number and name on all the work you hand in.
Start every question on a fresh piece of writing paper
Write in dark blue or black pen.
You may use a soft pencil for any diagrams, graphs or rough working.
Do not use staples, paper clips, highlighters, glue or correction fluid.

Answer **four** questions. **One** from each section.

You should make reference to appropriate examples studied in the field or the classroom, even where such examples are not specifically requested by the question.
Diagrams and sketch maps should be drawn whenever they serve to illustrate an answer.
The world outline map may be annotated and handed in with relevant answers.
You are reminded of the need for good English and clear presentation in your answers.
The number of the marks is given in brackets [ ] at the end of each question or part question.

On the **cover sheet** provided, include:
- Your name and index no.
- The question numbers of the question you have attempted in the boxes provided, and place the cover sheet as the top page over your answers to Section A.

Start each question on a fresh piece of paper. At the end of the examination, ***fasten your answers to each question separately***; with the cover page fastened as the top page for Question 1. Submit your answers to each section separately; with **four** bundles submitted.

This Question Paper consists of 5 printed pages, including this cover page.
The Insert consists of 13 printed pages.

Department of Geography
Anglo-Chinese Junior College
25 Dover Close East Singapore 139745

[Turn Over

© ACJC.

Section A – Geographical Investigation

1 A group of 20 18-year-old students undertook an investigation along the River Wye in the United Kingdom to ascertain the flood risk around the village of Winforton. The group wanted to find out the infiltration rates at two selected sites – Site P (1 kilometre away from and southwest of the Winforton village) and Site Q (1 kilometre away from and south of the Winforton village) – to determine the flood risk in these areas. They have also obtained the information from the local hydrology office that the area south of the Winforton Village where Site Q is located has experienced six floods in past five years.

The following hypothesis was selected for their investigation:

Hypothesis: The lower the infiltration rates, the higher the flood risk.

The students carried out the primary investigation at Sites P and Q in the study area in Resource 1 on 14 August 2017. The group also wanted to determine the effectiveness of the flood mitigation methods found along the River Wye. The group prepared the bi-polar analysis to determine the effectiveness of the levees and gabions for flood management. In order to support their analysis, the group also prepared a questionnaire survey for the residents of the Winforton Village to find out their perception of the effectiveness of the flood mitigation methods. Resource 2 shows the recording sheet for their bi-polar analysis for levees. Resource 3 shows the questionnaire survey the group has prepared for the pilot test for the survey.

(a) With reference to Resource 1, evaluate the suitability of the given hypothesis. **[4]**

(b) Explain how this group of students would minimise the impacts of their primary investigation at Sites P and Q shown in Resource 1. **[4]**

(c) Explain how the students might have carried out their primary fieldwork on investigating infiltration rates at Sites P and Q in Resource 1. **[7]**

(d) Suggest **four** field evidence that the students could look out for when examining the levees that would correspond to the scoring shown in the recording sheet in Resource 2. **[4]**

(e) During the pilot test for the questionnaire survey, the students concluded that they needed to improve their survey questions shown in Resource 3. Suggest how the survey questions in Resource 3 can be further improved. **[6]**

[Turn Over

Section B

Theme 1: Tropical Environments

Climate, Fluvial Processes and Landforms in Niger

2 Resource 4 shows the location and climograph of Niamey, the capital of Niger. Resource 5 shows the long profile of the Upper, Middle and Lower Niger River. Resource 6 shows a satellite image of the city of Niamey and the Middle Niger River. X is one of the gauging stations along the Middle Niger River in Resource 6.

(a) Describe and account for climatic characteristics of Niamey as shown in Resource 4. **[5]**

(b) Using information from Resource 5, describe the long profile of the Middle Niger River and suggest reasons for your description of the long profile. **[6]**

(c) Sketch a storm hydrograph for the Middle Niger River at Gauging Station X in Resource 6 following a rainfall event in August and explain its key features. **[6]**

(d) Using Resources 4, 6 and your own knowledge, to what extent does discharge play an important role in the development of the river pattern of the Middle Niger River in Area A in Resource 6? **[8]**

[Turn Over

Theme 2: Development, Economy and Environment

Water Scarcity

3 Resource 7 shows the relationship between GNP per capita and access to clean water in 10 less developed countries. Resource 8A shows the available water per person in Africa while Resource 8B shows the annual rainfall for Africa. Resource 9 shows a water conservation programme implemented in Nevada, a western U.S. state with a vast expanse of desert. Resource 10 shows the presence and construction of dams along the Mekong River in 2015.

(a) Describe the relationship between GNP per capita and the population with access to clean water as seen in Resource 7. **[4]**

Note: Relationship → Most students could not describe strength of relationship although exceptions were accepted. Another possible answer is the differing extent of change at different GNP levels.

2m: Positive/direct relationship + evidence
(-1m if evidence is not provided OR if the accurate term for description – positive/direct is not used)

2m: Strength of rs weak + evidence
(-1m if evidence is not provided. A good piece of evidence- Between the range of US$7200 to US$10000, countries have similar % access to clean water e.g. Guatemala at US$7200 with 94% access and Sri Lanka with approx. US$9600 and a 95% access to clean water.)

(b) Using Resource 7 and 8, and your own knowledge, evaluate the contribution of physical factors towards water scarcity. **[9]**

(c) Explain the benefits and limitations of water conservation programmes such as that shown in Resource 9. **[6]**

(d) Using evidence from Resource 10, and your own knowledge, explain why the construction of additional dams may not be a good solution to water scarcity issues for China. **[6]**

[Turn Over

Theme 3: Sustainable Development

Traffic congestion in Paris, France

4 Resource 11 shows the top ten most congested cities in the world in 2017. Resource 12 shows the level of car dependence in Paris in 2001.
Various efforts have been taken to combat traffic congestion in Paris. Resource 13 shows a station of *Vélib'*, a large-scale public bicycle-sharing scheme in Paris, launched in 2007. Resources 14A and 14B are photographs of the Lower Quay along River Seine, before and after a recent urban policy change in 2017 to ban vehicles on selected roads.

(a) Compare the ranks of cities as shown in Resource 11. **[4]**

(b) With reference to Resource 12, describe the pattern of car-dependence for Paris. **[4]**

(c) Suggest reasons for the pattern of car dependence for Paris as seen in Resource 12. **[4]**

(d) With reference to Resources 11, 13 and your own knowledge, evaluate whether public bicycle-sharing scheme aid in reducing car-dependence for a developed city like Paris. **[7]**

(e) Using evidence from Resources 14A and 14B, explain possible effects of the urban change shown in Resource 14B on urban liveability for Paris. **[6]**

End]

ANGLO-CHINESE JUNIOR COLLEGE
JC 2 Preliminary Examinations 2018

GEOGRAPHY **9751/02**
Higher 2

INSERT

Time: 3 hours **24 August 2018 (Friday)**

READ THESE INSTRUCTIONS FIRST

This Insert contains all the Resources referred to in the questions.

This Insert consists of 13 printed pages.

Department of Geography
Anglo-Chinese Junior College
25 Dover Close East Singapore 139745

[Turn Over

© ACJC.

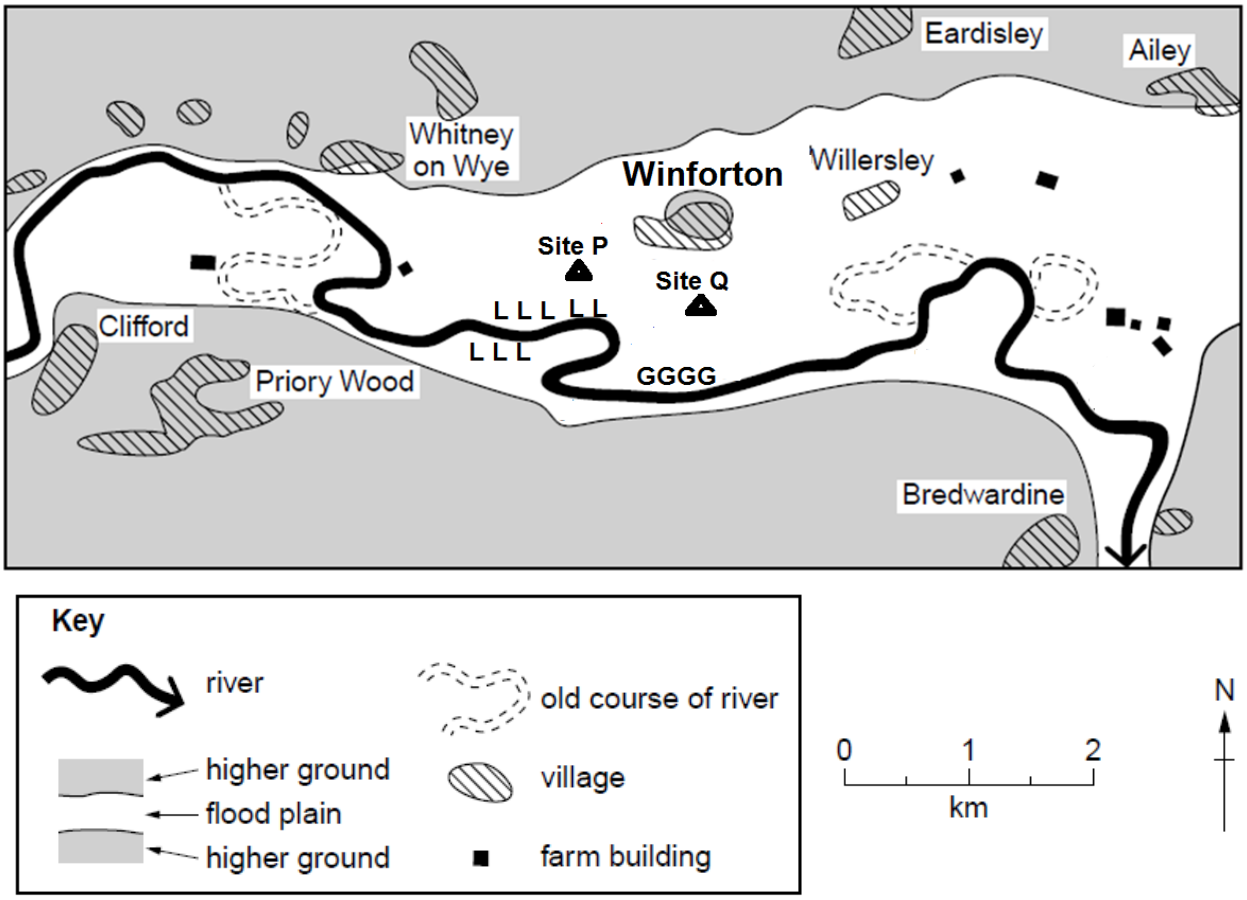

Resource 1 for Question 1

Location of the Winforton Village and River Wye

L = Levees
G = Gabion (a basket or container filled with stones and rocks)

Resource 2 for Question 1

Bi-polar analysis for levees

Bi-polar analysis for effectiveness of Levees (Southwest of Winforton Village)

Negative factors	-3	-2	-1	1	2	3	Positive factors
Vulnerable to over-topping		✓					Effective against overtopping
Badly maintained	✓						Very well maintained
Prevents public access to river					✓		No limit on public access to river

[Turn Over

Resource 3 for Question 1

Questionnaire Survey for the residents of WInforton Village

Introduction: *I am doing a geography project on the effectiveness of flood mitigation methods. This interview is likely to take 15 minutes.*

1) **Age:** _____
2) **Gender:** _____
3) **Employment status:** _____
4) **Household income (gross):** _____

5) **How long have you stayed in this house? (please tick accordingly)**

☐ **less than 2 years** ☐ **between 2 and 5 years** ☐ **more than 5 years**

6) **How effective are the levees built in the southwest of Winforton Village? Give a number. 0- Being not effective at all and 10 – Being very effective**

0	1	2	3	4	5	6	7	8	9	10

Give reasons for your number:

_____

_____

7) **How effective are the gabions built in the south of Winforton Village? Give a number. 0- Being not effective at all and 10 – Being very effective**

0	1	2	3	4	5	6	7	8	9	10

Give reasons for your number:

_____

_____

8) **When was the last time this area was flooded? Please tick accordingly.**

☐ **less than 2 years ago**

☐ **between 2 and 5 years ago**

☐ **more than 5 years**

9) **What kind of hard engineering and/or soft engineering methods need(s) to be adopted to enhance the effectiveness of the overall flood mitigation in this area?**

_____

_____

_____

[Turn Over

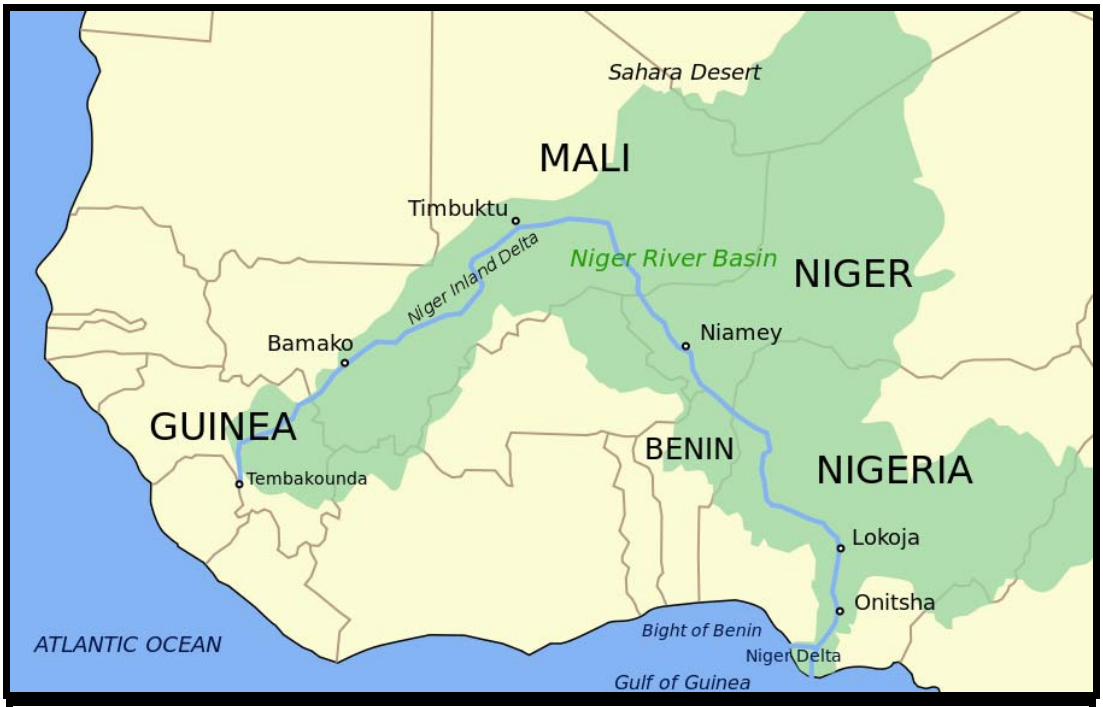

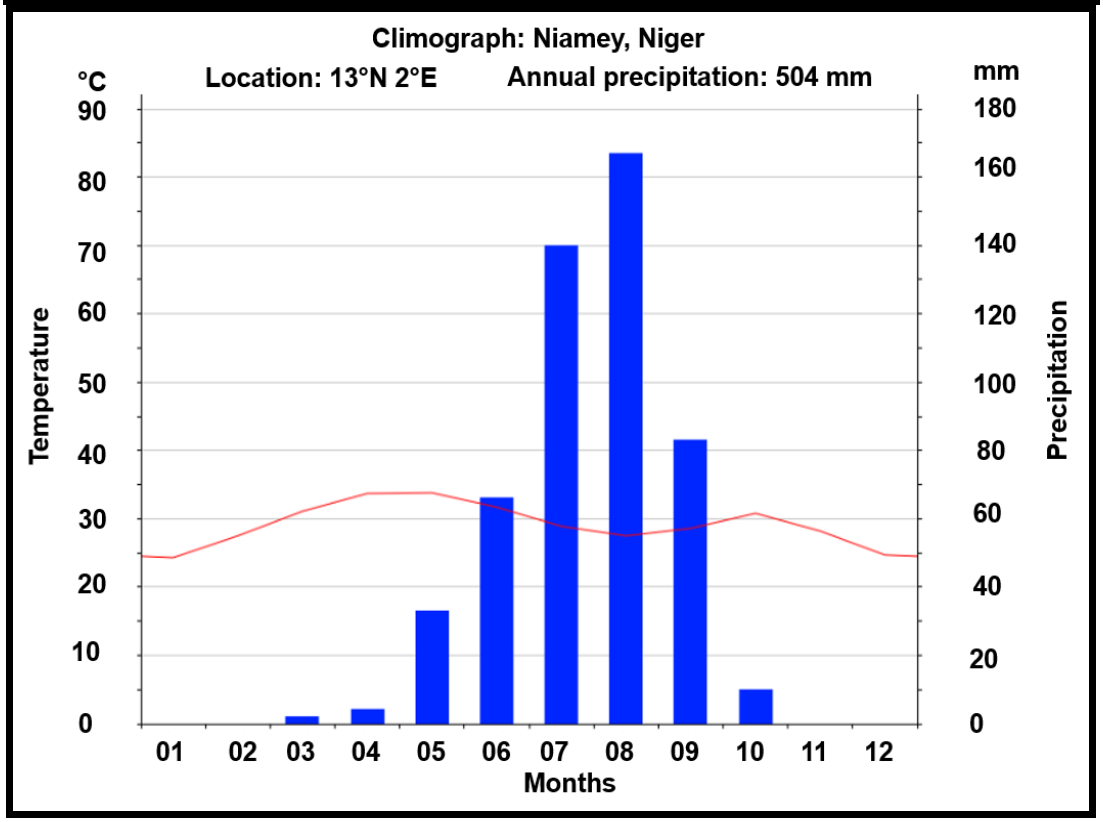

Resource 4 for Question 2

Location and Climograph of Niamey, Niger

Source: https://simple.wikipedia.org/wiki/Niger_River#/media/File:Niger_river_map.svg
https://en.climate-data.org/location/497/

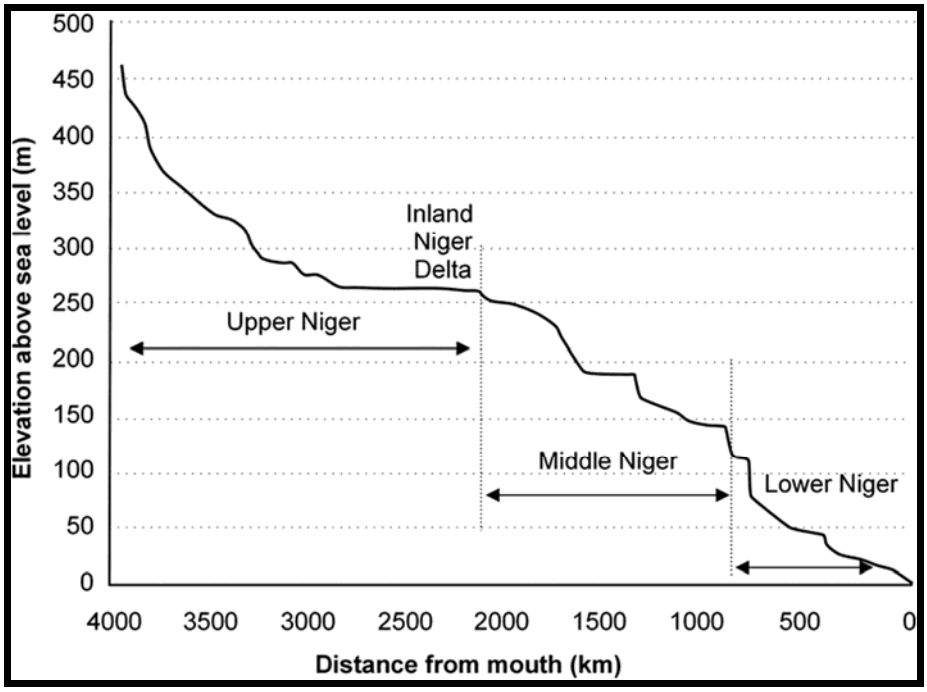

Resource 5 for Question 2

Long profile of the Upper, Middle and Lower Niger River

Source: http://sp.lyellcollection.org/content/386/1/327

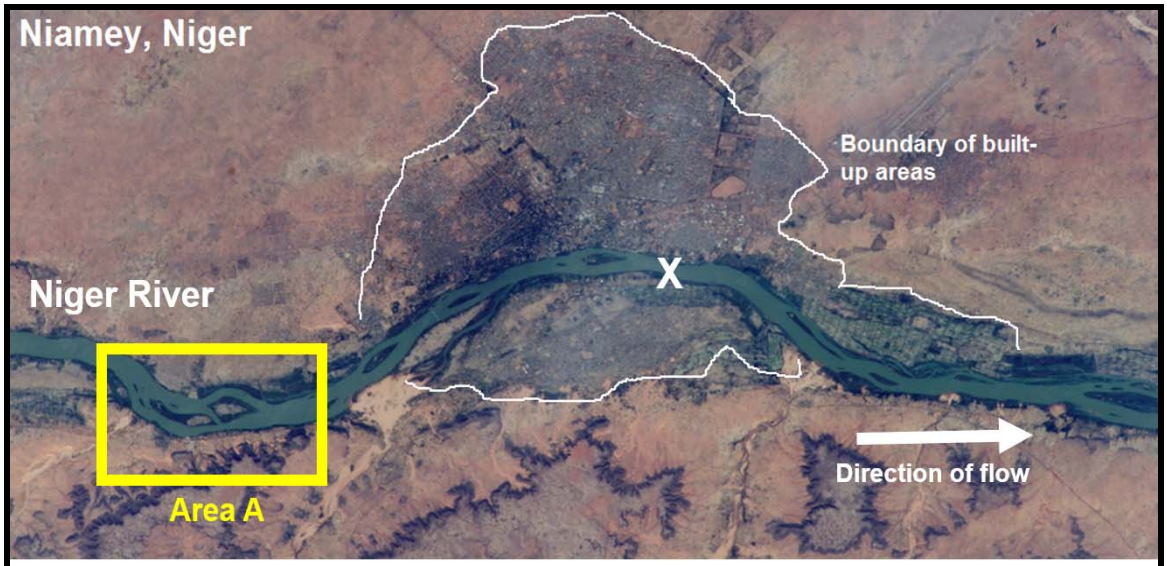

Resource 6 for Question 2

Satellite image of Niamey and Middle Niger River

X = Gauging Station

Source: https://en.wikipedia.org/wiki/Niamey

[Turn over

Resource 7 for Question 3

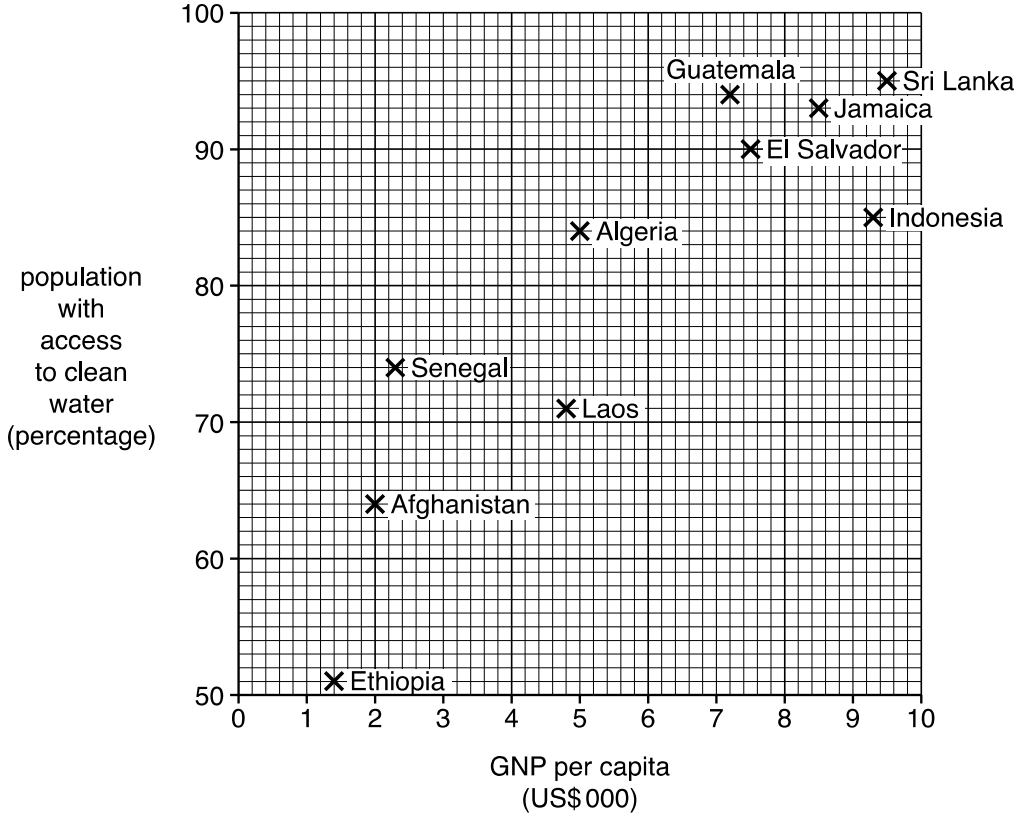

Relationship between GNP per capita and access to clean water

[Turn over

Resource 8 for Question 3

Available water per person per year and annual rainfall in Africa

Resource 8A for Question 3

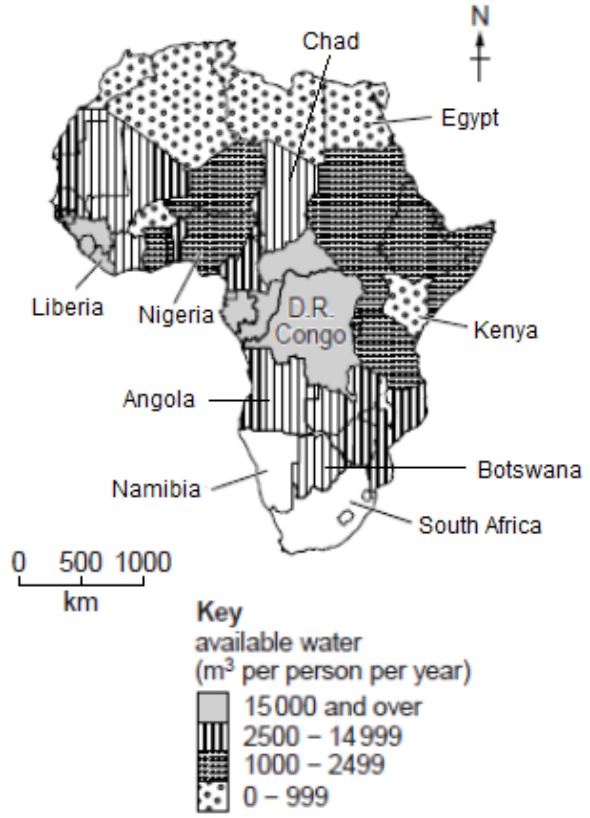

Resource 8B for Question 3

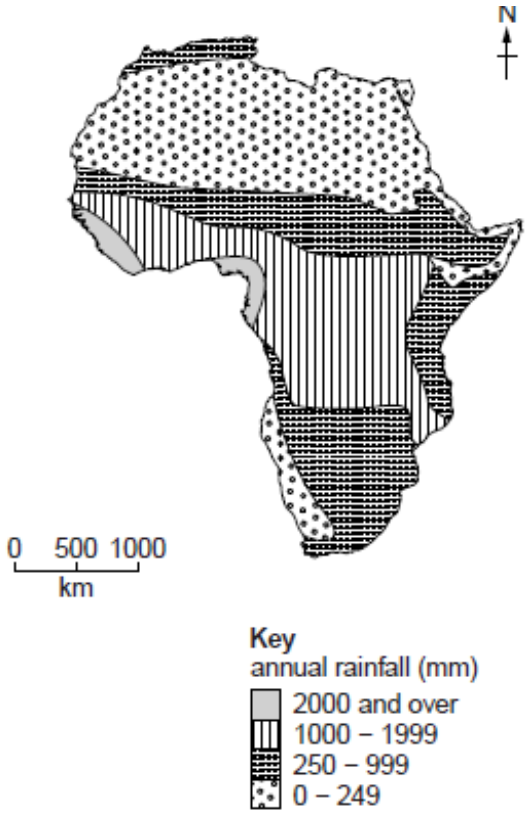

[Turn over

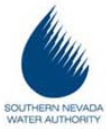

Resource 9 for Question 3

Water conservation programme implemented in Southern Nevada

MANDATORY WATERING RESTRICTIONS

Mandatory restrictions mean you may run sprinklers only on the assigned day(s) for your watering group. Check your bill for your watering days, visit **snwa.com** or call your water provider. Post this schedule by your watering clock.

My assigned group: _____

Watering Group	Winter November - February	Spring / Fall March - April / September - October	Summer May - August
A	Monday	Monday, Wednesday, Friday	**Any** Day
B	Tuesday	Tuesday, Thursday, Saturday	**Any** Day
C	Wednesday	Monday, Wednesday, Friday	**Any** Day
D	Thursday	Tuesday, Thursday, Saturday	**Any** Day
E	Friday	Monday, Wednesday, Friday	**Any** Day
F	Saturday	Tuesday, Thursday, Saturday	**Any** Day

Run sprinklers 3 times, 4 minutes per cycle on your assigned day(s). For drip systems, see inside.

[Turn over

Resource 10 for Question 3

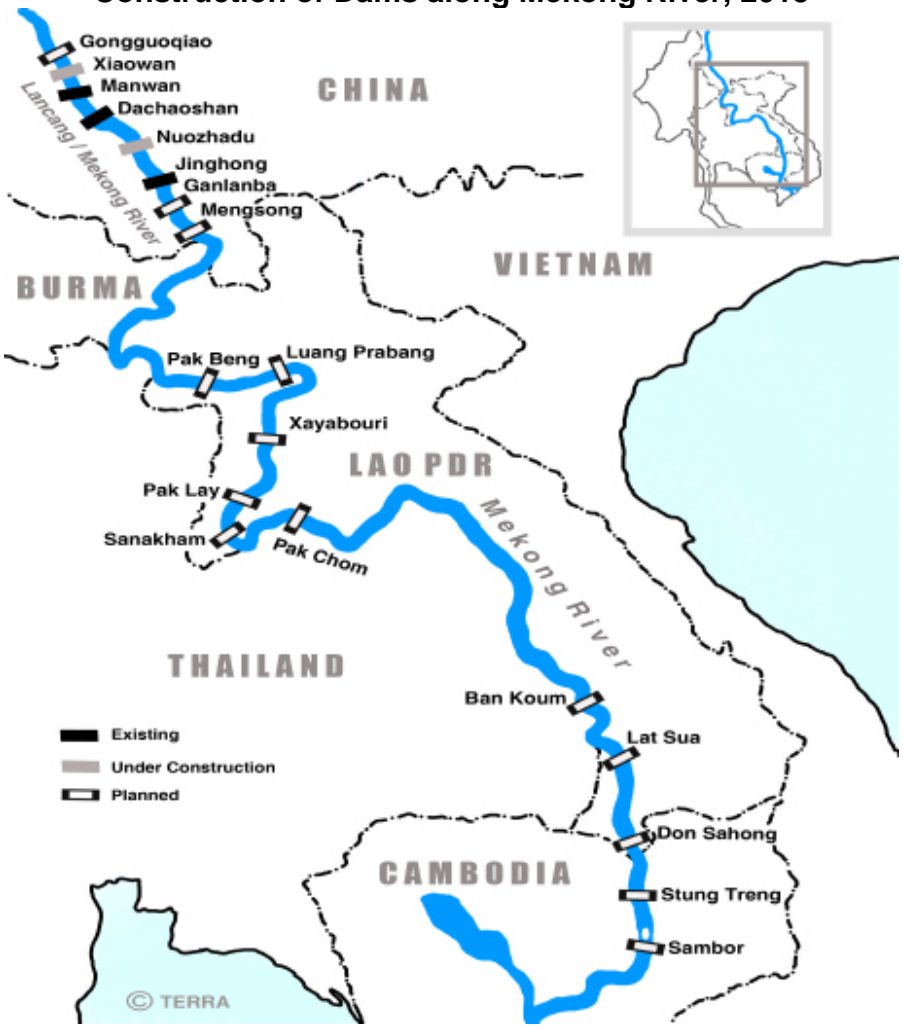

Construction of Dams along Mekong River, 2015

[Turn over

Resource 11 for Question 4

Top 10 most congested cities in the world, 2017

2017 Rank	Global City	Country	Continent	2017 Hours Spent in Congestion	Percentage of Total Drive Time in Congestion
1	Los Angeles	U.S.	North America	102	12%
2	Moscow	Russia	Europe	91	26%
2	New York City	U.S.	North America	91	13%
4	Sao Paulo	Brazil	South America	86	22%
5	San Francisco	U.S.	North America	79	12%
6	Bogota	Colombia	South America	75	30%
7	London	U.K.	Europe	74	13%
8	Atlanta	U.S.	North America	70	10%
9	Paris	France	Europe	69	13%
10	Miami	U.S.	North America	64	9%

Resource 12 for Question 4

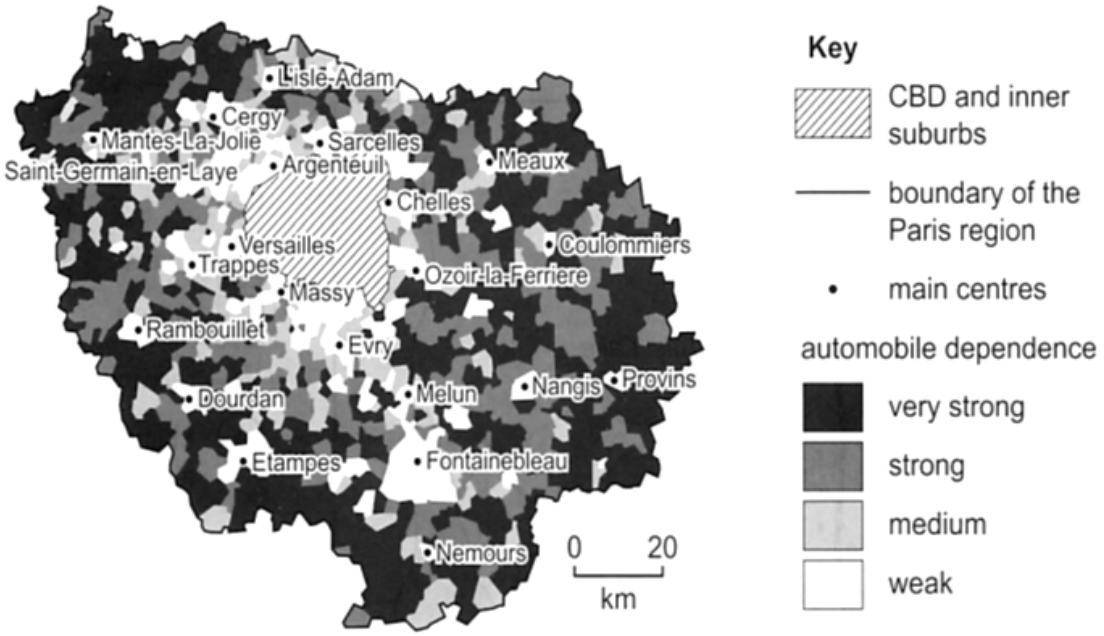

Car dependence in the Paris, France, 2001

*Car dependence is defined as the need for the use of a car to travel to work, shop and see friends and family.

[Turn over

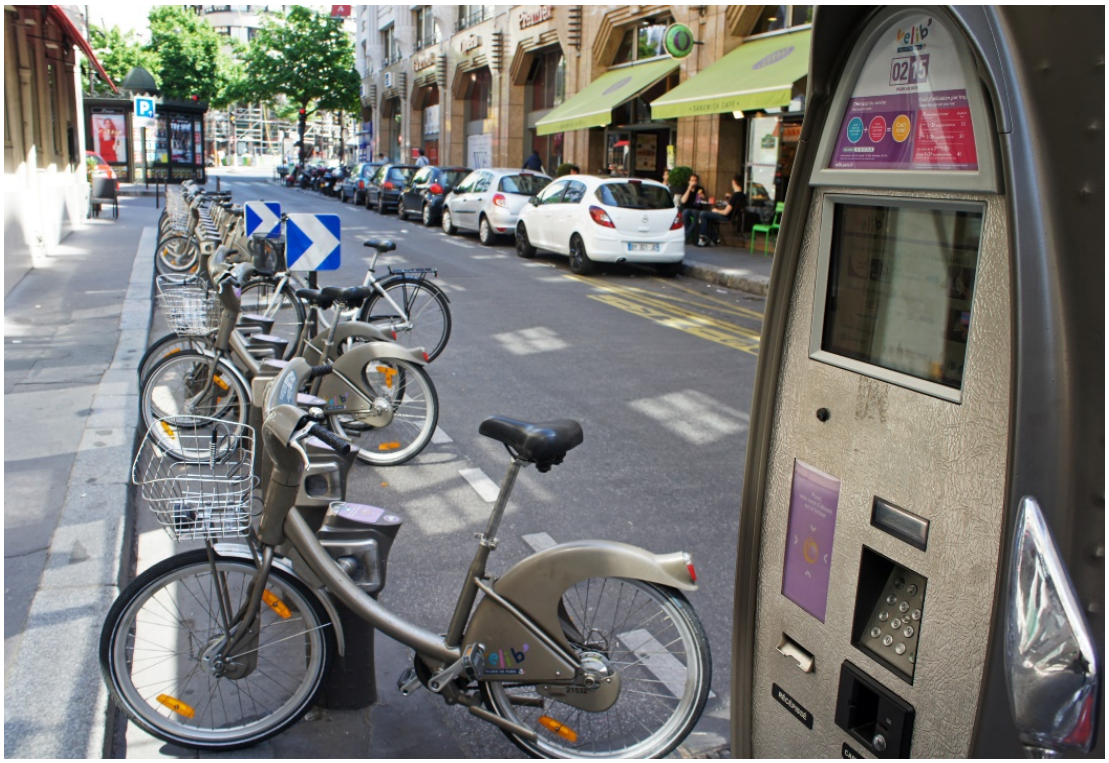

Resource 13 for Question 4

A station of *Vélib'*, the public bicycle-sharing scheme in Paris

The *Vélib'* consists of a network of 1,800 bicycle stations, which are available 24 hours a day all year round. These are located every 300 meters in Paris. Each station consists of a central terminal to make payment for rental and bicycle posts for the docking of bicycles. The first 30 minutes of each trip are free of charge and subsequently, the next half-hour costs 1€, third half-hour 2€, and 4€ for every half-hour thereafter.

Resources 14A and 14B for Question 4

Resource 14A

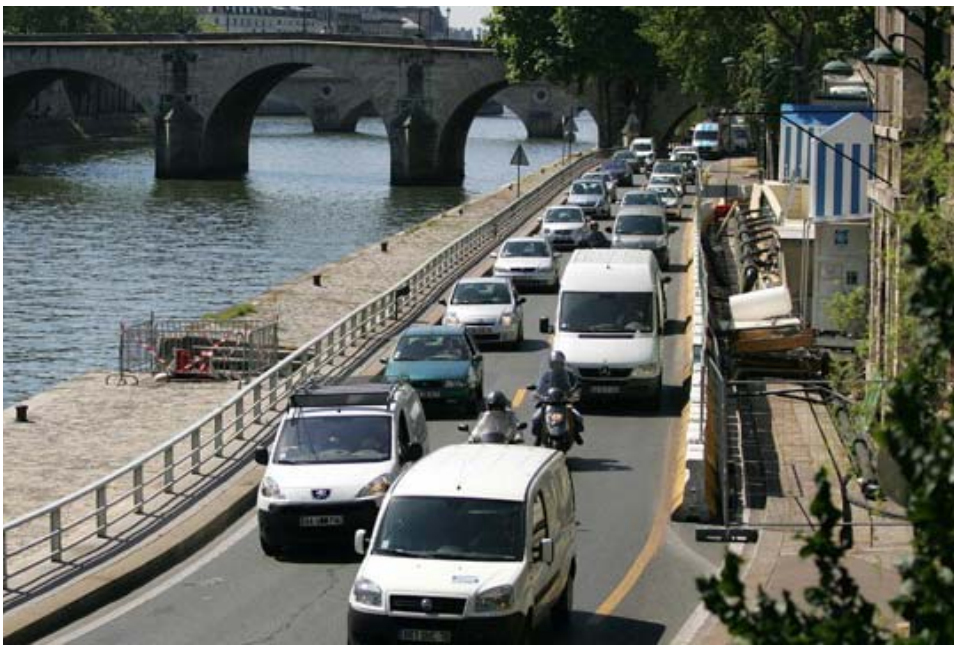

2008: Part of River Seine's Lower Quay, before urban change

Resource 14B

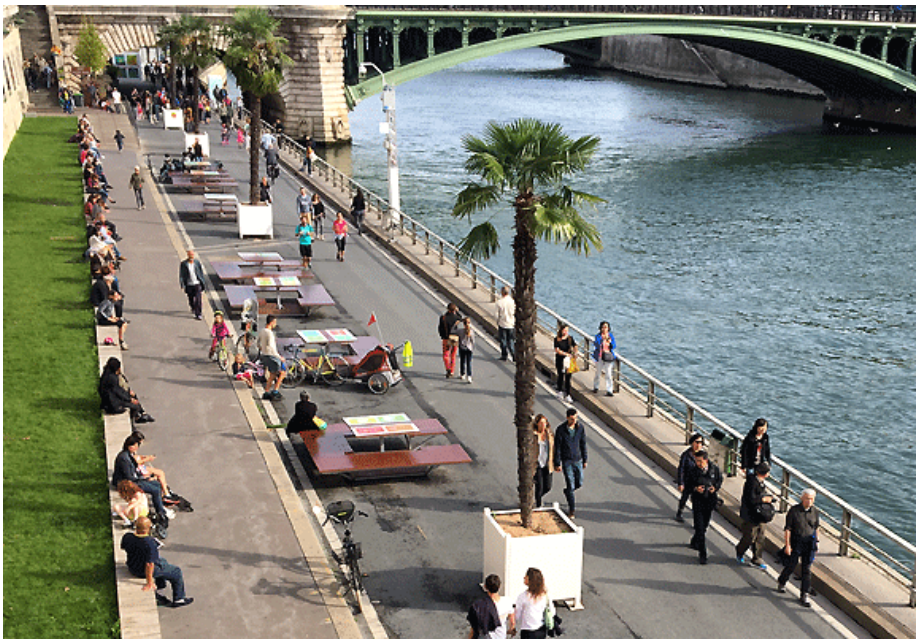

2018: Part of River Seine's Lower Quay, after urban change

End]